8

MOMENTUM, IMPULSE, AND COLLISIONS

8.1. **IDENTIFY** and **SET UP:** $p = mv$. $K = \frac{1}{2}mv^2$.

EXECUTE: (a) $p = (10{,}000\text{ kg})(12.0\text{ m/s}) = 1.20\times10^5\text{ kg}\cdot\text{m/s}$

(b) (i) $v = \dfrac{p}{m} = \dfrac{1.20\times10^5\text{ kg}\cdot\text{m/s}}{2000\text{ kg}} = 60.0\text{ m/s}$. (ii) $\frac{1}{2}m_\text{T}v_\text{T}^2 = \frac{1}{2}m_\text{SUV}v_\text{SUV}^2$, so

$$v_\text{SUV} = \sqrt{\frac{m_\text{T}}{m_\text{SUV}}}v_\text{T} = \sqrt{\frac{10{,}000\text{ kg}}{2000\text{ kg}}}(12.0\text{ m/s}) = 26.8\text{ m/s}$$

EVALUATE: The SUV must have less speed to have the same kinetic energy as the truck than to have the same momentum as the truck.

8.2. **IDENTIFY:** Each momentum component is the mass times the corresponding velocity component.
SET UP: Let $+x$ be along the horizontal motion of the shotput. Let $+y$ be vertically upward.
$v_x = v\cos\theta$, $v_y = v\sin\theta$.

EXECUTE: The horizontal component of the initial momentum is

$$p_x = mv_x = mv\cos\theta = (7.30\text{ kg})(15.0\text{ m/s})\cos 40.0° = 83.9\text{ kg}\cdot\text{m/s}.$$

The vertical component of the initial momentum is

$$p_y = mv_y = mv\sin\theta = (7.30\text{ kg})(15.0\text{ m/s})\sin 40.0° = 70.4\text{ kg}\cdot\text{m/s}.$$

EVALUATE: The initial momentum is directed at $40.0°$ above the horizontal.

8.3. **IDENTIFY** and **SET UP:** $p = mv$. $K = \frac{1}{2}mv^2$.

EXECUTE: **(a)** $v = \dfrac{p}{m}$ and $K = \frac{1}{2}m\left(\dfrac{p}{m}\right)^2 = \dfrac{p^2}{2m}$.

(b) $K_\text{c} = K_\text{b}$ and the result from part (a) gives $\dfrac{p_\text{c}^2}{2m_\text{c}} = \dfrac{p_\text{b}^2}{2m_\text{b}}$. $p_\text{b} = \sqrt{\dfrac{m_\text{b}}{m_\text{c}}}p_\text{c} = \sqrt{\dfrac{0.145\text{ kg}}{0.040\text{ kg}}}p_\text{c} = 1.90p_\text{c}$. The baseball has the greater magnitude of momentum. $p_\text{c}/p_\text{b} = 0.526$.

(c) $p^2 = 2mK$ so $p_\text{m} = p_\text{w}$ gives $2m_\text{m}K_\text{m} = 2m_\text{w}K_\text{w}$. $w = mg$, so $w_\text{m}K_\text{m} = w_\text{w}K_\text{w}$.

$$K_\text{w} = \left(\frac{w_\text{m}}{w_\text{w}}\right)K_\text{m} = \left(\frac{700\text{ N}}{450\text{ N}}\right)K_\text{m} = 1.56K_\text{m}.$$

The woman has greater kinetic energy. $K_\text{m}/K_\text{w} = 0.641$.

EVALUATE: For equal kinetic energy, the more massive object has the greater momentum. For equal momenta, the less massive object has the greater kinetic energy.

8.4.

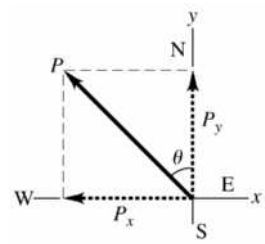

Figure 8.4

IDENTIFY: For each object $\vec{p} = m\vec{v}$ and the net momentum of the system is $\vec{P} = \vec{p}_A + \vec{p}_B$. The momentum vectors are added by adding components. The magnitude and direction of the net momentum is calculated from its x and y components.

© Copyright 2012 Pearson Education, Inc. All rights reserved. This material is protected under all copyright laws as they currently exist. No portion of this material may be reproduced, in any form or by any means, without permission in writing from the publisher.

SET UP: Let object A be the pickup and object B be the sedan. $v_{Ax} = -14.0$ m/s, $v_{Ay} = 0$. $v_{Bx} = 0$, $v_{By} = +23.0$ m/s.

EXECUTE: **(a)** $P_x = p_{Ax} + p_{Bx} = m_A v_{Ax} + m_B v_{Bx} = (2500\text{ kg})(-14.0\text{ m/s}) + 0 = -3.50\times10^4\text{ kg}\cdot\text{m/s}$

$$P_y = p_{Ay} + p_{By} = m_A v_{Ay} + m_B v_{By} = (1500\text{ kg})(+23.0\text{ m/s}) = +3.45\times10^4\text{ kg}\cdot\text{m/s}$$

(b) $P = \sqrt{P_x^2 + P_y^2} = 4.91\times10^4\text{ kg}\cdot\text{m/s}$. From Figure 8.4, $\tan\theta = \left|\dfrac{P_x}{P_y}\right| = \dfrac{3.50\times10^4\text{ kg}\cdot\text{m/s}}{3.45\times10^4\text{ kg}\cdot\text{m/s}}$ and $\theta = 45.4°$.

The net momentum has magnitude $4.91\times10^4\text{ kg}\cdot\text{m/s}$ and is directed at $45.4°$ west of north.

EVALUATE: The momenta of the two objects must be added as vectors. The momentum of one object is west and the other is north. The momenta of the two objects are nearly equal in magnitude, so the net momentum is directed approximately midway between west and north.

8.5. **IDENTIFY:** For each object, $\vec{p} = m\vec{v}$ and $K = \frac{1}{2}mv^2$. The total momentum is the vector sum of the momenta of each object. The total kinetic energy is the scalar sum of the kinetic energies of each object.

SET UP: Let object A be the 110 kg lineman and object B the 125 kg lineman. Let $+x$ be to the right, so $v_{Ax} = +2.75$ m/s and $v_{Bx} = -2.60$ m/s.

EXECUTE: **(a)** $P_x = m_A v_{Ax} + m_B v_{Bx} = (110\text{ kg})(2.75\text{ m/s}) + (125\text{ kg})(-2.60\text{ m/s}) = -22.5\text{ kg}\cdot\text{m/s}$. The net momentum has magnitude $22.5\text{ kg}\cdot\text{m/s}$ and is directed to the left.

(b) $K = \frac{1}{2}m_A v_A^2 + \frac{1}{2}m_B v_B^2 = \frac{1}{2}(110\text{ kg})(2.75\text{ m/s})^2 + \frac{1}{2}(125\text{ kg})(2.60\text{ m/s})^2 = 838\text{ J}$

EVALUATE: The kinetic energy of an object is a scalar and is never negative. It depends only on the magnitude of the velocity of the object, not on its direction. The momentum of an object is a vector and has both magnitude and direction. When two objects are in motion, their total kinetic energy is greater than the kinetic energy of either one. But if they are moving in opposite directions, the net momentum of the system has a smaller magnitude than the magnitude of the momentum of either object.

8.6. **IDENTIFY:** We know the contact time of the ball with the racket, the change in velocity of the ball, and the mass of the ball. From this information we can use the fact that the impulse is equal to the change in momentum to find the force exerted on the ball by the racket.

SET UP: $J_x = \Delta p_x$ and $J_x = F_x\Delta t$. In part (a), take the $+x$ direction to be along the final direction of motion of the ball. The initial speed of the ball is zero. In part (b), take the $+x$ direction to be in the direction the ball is traveling before it is hit by the opponent's racket.

EXECUTE: **(a)** $J_x = mv_{2x} - mv_{1x} = (57\times10^{-3}\text{kg})(73.14\text{ m/s} - 0) = 4.2\text{ kg}\cdot\text{m/s}$. Using $J_x = F_x\Delta t$ gives

$$F_x = \frac{J_x}{\Delta t} = \frac{4.2\text{ kg}\cdot\text{m/s}}{30.0\times10^{-3}\text{s}} = 140\text{ N}.$$

(b) $J_x = mv_{2x} - mv_{1x} = (57\times10^{-3}\text{kg})(-55\text{ m/s} - 73.14\text{ m/s}) = -7.3\text{ kg}\cdot\text{m/s}$.

$$F_x = \frac{J_x}{\Delta t} = \frac{-7.3\text{ kg}\cdot\text{m/s}}{30.0\times10^{-3}\text{s}} = -240\text{ N}.$$

EVALUATE: The signs of J_x and F_x show their direction. $140\text{ N} = 31\text{ lb}$. This very attainable force has a large effect on the light ball. 140 N is 250 times the weight of the ball.

© Copyright 2012 Pearson Education, Inc. All rights reserved. This material is protected under all copyright laws as they currently exist. No portion of this material may be reproduced, in any form or by any means, without permission in writing from the publisher.

8.7. **IDENTIFY:** The average force on an object and the object's change in momentum are related by Eq. 8.9. The weight of the ball is $w = mg$.

SET UP: Let $+x$ be in the direction of the final velocity of the ball, so $v_{1x} = 0$ and $v_{2x} = 25.0$ m/s.

EXECUTE: $(F_{\text{av}})_x(t_2 - t_1) = mv_{2x} - mv_{1x}$ gives $(F_{\text{av}})_x = \dfrac{mv_{2x} - mv_{1x}}{t_2 - t_1} = \dfrac{(0.0450\text{ kg})(25.0\text{ m/s})}{2.00\times10^{-3}\text{ s}} = 562\text{ N}.$

$w = (0.0450\text{ kg})(9.80\text{ m/s}^2) = 0.441\text{ N}.$ The force exerted by the club is much greater than the weight of the ball, so the effect of the weight of the ball during the time of contact is not significant.

EVALUATE: Forces exerted during collisions typically are very large but act for a short time.

8.8. **IDENTIFY:** The change in momentum, the impulse and the average force are related by Eq. 8.9.

SET UP: Let the direction in which the batted ball is traveling be the $+x$ direction, so $v_{1x} = -45.0$ m/s and $v_{2x} = 55.0$ m/s.

EXECUTE: **(a)** $\Delta p_x = p_{2x} - p_{1x} = m(v_{2x} - v_{1x}) = (0.145\text{ kg})(55.0\text{ m/s} - [-45.0\text{ m/s}]) = 14.5\text{ kg}\cdot\text{m/s}.$

$J_x = \Delta p_x$, so $J_x = 14.5\text{ kg}\cdot\text{m/s}$. Both the change in momentum and the impulse have magnitude $14.5\text{ kg}\cdot\text{m/s}$.

(b) $(F_{\text{av}})_x = \dfrac{J_x}{\Delta t} = \dfrac{14.5\text{ kg}\cdot\text{m/s}}{2.00\times10^{-3}\text{ s}} = 7250\text{ N}.$

EVALUATE: The force is in the direction of the momentum change.

8.9. **IDENTIFY:** Use Eq. 8.9. We know the initial momentum and the impulse so can solve for the final momentum and then the final velocity.

SET UP: Take the *x*-axis to be toward the right, so $v_{1x} = +3.00$ m/s. Use Eq. 8.5 to calculate the impulse, since the force is constant.

EXECUTE: **(a)** $J_x = p_{2x} - p_{1x}$

$$J_x = F_x(t_2 - t_1) = (+25.0\text{ N})(0.050\text{ s}) = +1.25\text{ kg}\cdot\text{m/s}$$

Thus $p_{2x} = J_x + p_{1x} = +1.25\text{ kg}\cdot\text{m/s} + (0.160\text{ kg})(+3.00\text{ m/s}) = +1.73\text{ kg}\cdot\text{m/s}$

$$v_{2x} = \frac{p_{2x}}{m} = \frac{1.73\text{ kg}\cdot\text{m/s}}{0.160\text{ kg}} = +10.8\text{ m/s}\ (\text{to the right})$$

(b) $J_x = F_x(t_2 - t_1) = (-12.0\text{ N})(0.050\text{ s}) = -0.600\text{ kg}\cdot\text{m/s}$ (negative since force is to left)

$$p_{2x} = J_x + p_{1x} = -0.600\text{ kg}\cdot\text{m/s} + (0.160\text{ kg})(+3.00\text{ m/s}) = -0.120\text{ kg}\cdot\text{m/s}$$

$$v_{2x} = \frac{p_{2x}}{m} = \frac{-0.120\text{ kg}\cdot\text{m/s}}{0.160\text{ kg}} = -0.75\text{ m/s (to the left)}$$

EVALUATE: In part (a) the impulse and initial momentum are in the same direction and v_x increases. In part (b) the impulse and initial momentum are in opposite directions and the velocity decreases.

8.10. **IDENTIFY:** The impulse, change in momentum and change in velocity are related by Eq. 8.9.

SET UP: $F_y = 26{,}700$ N and $F_x = 0$. The force is constant, so $(F_{\text{av}})_y = F_y$.

EXECUTE: **(a)** $J_y = F_y\Delta t = (26{,}700\text{ N})(3.90\text{ s}) = 1.04\times10^5\text{ N}\cdot\text{s}.$

(b) $\Delta p_y = J_y = 1.04\times10^5\text{ kg}\cdot\text{m/s}.$

(c) $\Delta p_y = m\Delta v_y$. $\Delta v_y = \dfrac{\Delta p_y}{m} = \dfrac{1.04\times10^5\text{ kg}\cdot\text{m/s}}{95{,}000\text{ kg}} = 1.09\text{ m/s}.$

(d) The initial velocity of the shuttle isn't known. The change in kinetic energy is $\Delta K = K_2 - K_1 = \frac{1}{2}m(v_2^2 - v_1^2)$. It depends on the initial and final speeds and isn't determined solely by the change in speed.

EVALUATE: The force in the $+y$ direction produces an increase of the velocity in the $+y$ direction.

8.11. **IDENTIFY:** The force is not constant so $\vec{J} = \int_{t_1}^{t_2}\vec{F}dt$. The impulse is related to the change in velocity by Eq. 8.9.

SET UP: Only the *x* component of the force is nonzero, so $J_x = \int_{t_1}^{t_2}F_x dt$ is the only nonzero component of $\vec{J}$.

© Copyright 2012 Pearson Education, Inc. All rights reserved. This material is protected under all copyright laws as they currently exist. No portion of this material may be reproduced, in any form or by any means, without permission in writing from the publisher.

$$J_x = m(v_{2x} - v_{1x}).\ \ t_1 = 2.00\text{ s},\ \ t_2 = 3.50\text{ s}.$$

EXECUTE: **(a)** $A = \dfrac{F_x}{t^2} = \dfrac{781.25\text{ N}}{(1.25\text{ s})^2} = 500\text{ N/s}^2.$

(b) $J_x = \int_{t_1}^{t_2} At^2 dt = \frac{1}{3}A(t_2^3 - t_1^3) = \frac{1}{3}(500\text{ N/s}^2)([3.50\text{ s}]^3 - [2.00\text{ s}]^3) = 5.81\times10^3\text{ N}\cdot\text{s}.$

(c) $\Delta v_x = v_{2x} - v_{1x} = \dfrac{J_x}{m} = \dfrac{5.81\times10^3\text{ N}\cdot\text{s}}{2150\text{ kg}} = 2.70\text{ m/s}.$ The x component of the velocity of the rocket increases by 2.70 m/s.

EVALUATE: The change in velocity is in the same direction as the impulse, which in turn is in the direction of the net force. In this problem the net force equals the force applied by the engine, since that is the only force on the rocket.

8.12. **IDENTIFY:** Apply Eq. 8.9 to relate the change in momentum to the components of the average force on it.

SET UP: Let $+x$ be to the right and $+y$ be upward.

EXECUTE: $J_x = \Delta p_x = mv_{2x} - mv_{1x} = (0.145\text{ kg})(-[65.0\text{ m/s}]\cos30° - 50.0\text{ m/s}) = -15.4\text{ kg}\cdot\text{m/s}.$

$$J_y = \Delta p_y = mv_{2y} - mv_{1y} = (0.145\text{ kg})([65.0\text{ m/s}]\sin30° - 0) = 4.71\text{ kg}\cdot\text{m/s}$$

The horizontal component is $15.4\text{ kg}\cdot\text{m/s},$ to the left and the vertical component is $4.71\text{ kg}\cdot\text{m/s},$ upward.

$F_{\text{av-}x} = \dfrac{J_x}{\Delta t} = \dfrac{-15.4\text{ kg}\cdot\text{m/s}}{1.75\times10^{-3}\text{ s}} = -8800\text{ N}.$ $F_{\text{av-}y} = \dfrac{J_y}{\Delta t} = \dfrac{4.71\text{ kg}\cdot\text{m/s}}{1.75\times10^{-3}\text{ s}} = 2690\text{ N}.$

The horizontal component is 8800 N, to the left, and the vertical component is 2690 N, upward.

EVALUATE: The ball gains momentum to the left and upward and the force components are in these directions.

8.13. **IDENTIFY:** The force is constant during the 1.0 ms interval that it acts, so $\vec{J} = \vec{F}\Delta t.$

$\vec{J} = \vec{p}_2 - \vec{p}_1 = m(\vec{v}_2 - \vec{v}_1).$

SET UP: Let $+x$ be to the right, so $v_{1x} = +5.00\text{ m/s}.$ Only the x component of $\vec{J}$ is nonzero, and $J_x = m(v_{2x} - v_{1x}).$

EXECUTE: **(a)** The magnitude of the impulse is $J = F\Delta t = (2.50\times10^3\text{ N})(1.00\times10^{-3}\text{ s}) = 2.50\text{ N}\cdot\text{s}.$ The direction of the impulse is the direction of the force.

(b) (i) $v_{2x} = \dfrac{J_x}{m} + v_{1x}.$ $J_x = +2.50\text{ N}\cdot\text{s}.$ $v_{2x} = \dfrac{+2.50\text{ N}\cdot\text{s}}{2.00\text{ kg}} + 5.00\text{ m/s} = 6.25\text{ m/s}.$ The stone's velocity has magnitude 6.25 m/s and is directed to the right. (ii) Now $J_x = -2.50\text{ N}\cdot\text{s}$ and

$v_{2x} = \dfrac{-2.50\text{ N}\cdot\text{s}}{2.00\text{ kg}} + 5.00\text{ m/s} = 3.75\text{ m/s}.$ The stone's velocity has magnitude 3.75 m/s and is directed to the right.

EVALUATE: When the force and initial velocity are in the same direction the speed increases and when they are in opposite directions the speed decreases.

8.14. **IDENTIFY:** The force imparts an impulse to the forehead, which changes the momentum of the skater.

SET UP: $J_x = \Delta p_x$ and $J_x = F_x\Delta t.$ With $A = 1.5\times10^{-4}\text{ m}^2,$ the maximum force without breaking the bone is $(1.5\times10^{-4}\text{ m}^2)(1.03\times10^8\text{ N/m}^2) = 1.5\times10^4\text{ N}.$ Set the magnitude of the average force F_{av} during the collision equal to this value. Use coordinates where $+x$ is in his initial direction of motion. F_x is opposite to this direction, so $F_x = -1.5\times10^4\text{ N}.$

EXECUTE: $J_x = F_x\,\Delta t = (-1.5\times10^4\text{ N})(10.0\times10^{-3}\text{ s}) = -150.0\text{ N}\cdot\text{s}.$ $J_x = mx_{2x} - mx_{1x}$ and

$v_{2x} = 0.$ $v_{1x} = -\dfrac{J_x}{m} = -\dfrac{-150\text{ N}\cdot\text{s}}{70\text{ kg}} = 2.1\text{ m/s}.$

EVALUATE: This speed is about the same as a jog. However, in most cases the skater would not be completely stopped, so in that case a greater speed would not result in injury.

© Copyright 2012 Pearson Education, Inc. All rights reserved. This material is protected under all copyright laws as they currently exist. No portion of this material may be reproduced, in any form or by any means, without permission in writing from the publisher.

8.15. **IDENTIFY:** The player imparts an impulse to the ball which gives it momentum, causing it to go upward.
SET UP: Take $+y$ to be upward. Use the motion of the ball after it leaves the racket to find its speed just after it is hit. After it leaves the racket $a_y = -g$. At the maximum height $v_y = 0$. Use $J_y = \Delta p_y$ and the kinematics equation $v_y^2 = v_{0y}^2 + 2a_y(y - y_0)$ for constant acceleration.
EXECUTE: $v_y^2 = v_{0y}^2 + 2a_y(y - y_0)$ gives $v_{0y} = \sqrt{-2a_y(y - y_0)} = \sqrt{-2(-9.80\text{ m/s}^2)(5.50\text{ m})} = 10.4\text{ m/s}$.
For the interaction with the racket $v_{1y} = 0$ and $v_{2y} = 10.4$ m/s.
$J_y = mv_{2y} - mv_{1y} = (57\times10^{-3}\text{ kg})(10.4\text{ m/s} - 0) = 0.593\text{ kg}\cdot\text{m/s}$.
EVALUATE: We could have found the initial velocity using energy conservation instead of free-fall kinematics.

8.16. **IDENTIFY:** We know the force acting on a box as a function of time and its initial momentum and want to find its momentum at a later time. The target variable is the final momentum.
SET UP: Use $\int_{t_1}^{t_2} \vec{F}(t)dt = \vec{p}_2 - \vec{p}_1$ to find $\vec{p}_2$ since we know $\vec{p}_1$ and $\vec{F}(t)$.
EXECUTE: $\vec{p}_1 = (-3.00\text{ kg}\cdot\text{m/s})\hat{i} + (4.00\text{ kg}\cdot\text{m/s})\hat{j}$ at $t_1 = 0$, and $t_2 = 2.00$ s. Work with the components of the force and momentum. $\int_{t_1}^{t_2} F_x(t)dt = (0.280\text{ N/s})\int_{t_1}^{t_2} t\,dt = (0.140\text{ N/s})t_2^2 = 0.560\text{ N}\cdot\text{s}$
$p_{2x} = p_{1x} + 0.560\text{ N}\cdot\text{s} = -3.00\text{ kg}\cdot\text{m/s} + 0.560\text{ N}\cdot\text{s} = -2.44\text{ kg}\cdot\text{m/s}$.
$\int_{t_1}^{t_2} F_y(t)dt = (-0.450\text{ N/s}^2)\int_{t_1}^{t_2} t^2dt = (-0.150\text{ N/s}^2)t_2^3 = -1.20\text{ N}\cdot\text{s}$.
$p_{2y} = p_{1y} + (-1.20\text{ N}\cdot\text{s}) = 4.00\text{ kg}\cdot\text{m/s} + (-1.20\text{ N}\cdot\text{s}) = +2.80\text{ kg}\cdot\text{m/s}$. So
$\vec{p}_2 = (-2.44\text{ kg}\cdot\text{m/s})\hat{i} + (2.80\text{ kg}\cdot\text{m/s})\hat{j}$
EVALUATE: Since the given force has *x* and *y* components, it changes both components of the box's momentum.

8.17. **IDENTIFY:** Since the rifle is loosely held there is no net external force on the system consisting of the rifle, bullet and propellant gases and the momentum of this system is conserved. Before the rifle is fired everything in the system is at rest and the initial momentum of the system is zero.
SET UP: Let $+x$ be in the direction of the bullet's motion. The bullet has speed $601\text{ m/s} - 1.85\text{ m/s} = 599\text{ m/s}$ relative to the earth. $P_{2x} = p_{rx} + p_{bx} + p_{gx}$, the momenta of the rifle, bullet and gases. $v_{rx} = -1.85$ m/s and $v_{bx} = +599$ m/s.
EXECUTE: $P_{2x} = P_{1x} = 0$. $p_{rx} + p_{bx} + p_{gx} = 0$.
$p_{gx} = -p_{rx} - p_{bx} = -(2.80\text{ kg})(-1.85\text{ m/s}) - (0.00720\text{ kg})(599\text{ m/s})$ and
$p_{gx} = +5.18\text{ kg}\cdot\text{m/s} - 4.31\text{ kg}\cdot\text{m/s} = 0.87\text{ kg}\cdot\text{m/s}$. The propellant gases have momentum $0.87\text{ kg}\cdot\text{m/s}$, in the same direction as the bullet is traveling.
EVALUATE: The magnitude of the momentum of the recoiling rifle equals the magnitude of the momentum of the bullet plus that of the gases as both exit the muzzle.

8.18. **IDENTIFY:** Apply conservation of momentum to the system of the astronaut and tool.
SET UP: Let *A* be the astronaut and *B* be the tool. Let $+x$ be the direction in which she throws the tool, so $v_{B2x} = +3.20$ m/s. Assume she is initially at rest, so $v_{A1x} = v_{B1x} = 0$. Solve for v_{A2x}.
EXECUTE: $P_{1x} = P_{2x}$. $P_{1x} = m_A v_{A1x} + m_B v_{B1x} = 0$. $P_{2x} = m_A v_{A2x} + m_B v_{B2x} = 0$ and
$v_{A2x} = -\dfrac{m_B v_{A2x}}{m_A} = -\dfrac{(2.25\text{ kg})(3.20\text{ m/s})}{68.5\text{ kg}} = -0.105\text{ m/s}$. Her speed is 0.105 m/s and she moves opposite to the direction in which she throws the tool.
EVALUATE: Her mass is much larger than that of the tool, so to have the same magnitude of momentum as the tool her speed is much less.

© Copyright 2012 Pearson Education, Inc. All rights reserved. This material is protected under all copyright laws as they currently exist. No portion of this material may be reproduced, in any form or by any means, without permission in writing from the publisher.

8.19. **IDENTIFY:** Since drag effects are neglected there is no net external force on the system of squid plus expelled water and the total momentum of the system is conserved. Since the squid is initially at rest, with the water in its cavity, the initial momentum of the system is zero. For each object, $K = \frac{1}{2}mv^2$.

SET UP: Let A be the squid and B be the water it expels, so $m_A = 6.50\text{ kg} - 1.75\text{ kg} = 4.75\text{ kg}$. Let $+x$ be the direction in which the water is expelled. $v_{A2x} = -2.50\text{ m/s}$. Solve for v_{B2x}.

EXECUTE: **(a)** $P_{1x} = 0$. $P_{2x} = P_{1x}$, so $0 = m_A v_{A2x} + m_B v_{B2x}$.

$$v_{B2x} = -\frac{m_A v_{A2x}}{m_B} = -\frac{(4.75\text{ kg})(-2.50\text{ m/s})}{1.75\text{ kg}} = +6.79\text{ m/s}.$$

(b) $K_2 = K_{A2} + K_{B2} = \frac{1}{2}m_A v_{A2}^2 + \frac{1}{2}m_B v_{B2}^2 = \frac{1}{2}(4.75\text{ kg})(2.50\text{ m/s})^2 + \frac{1}{2}(1.75\text{ kg})(6.79\text{ m/s})^2 = 55.2\text{ J}$. The initial kinetic energy is zero, so the kinetic energy produced is $K_2 = 55.2\text{ J}$.

EVALUATE: The two objects end up with momenta that are equal in magnitude and opposite in direction, so the total momentum of the system remains zero. The kinetic energy is created by the work done by the squid as it expels the water.

8.20. **IDENTIFY:** Apply conservation of momentum to the system of you and the ball. In part (a) both objects have the same final velocity.

SET UP: Let $+x$ be in the direction the ball is traveling initially. $m_A = 0.400\text{ kg}$ (ball). $m_B = 70.0\text{ kg}$ (you).

EXECUTE: **(a)** $P_{1x} = P_{2x}$ gives $(0.400\text{ kg})(10.0\text{ m/s}) = (0.400\text{ kg} + 70.0\text{ kg})v_2$ and $v_2 = 0.0568\text{ m/s}$.

(b) $P_{1x} = P_{2x}$ gives $(0.400\text{ kg})(10.0\text{ m/s}) = (0.400\text{ kg})(-8.00\text{ m/s}) + (70.0\text{ kg})v_{B2}$ and $v_{B2} = 0.103\text{ m/s}$.

EVALUATE: When the ball bounces off it has a greater change in momentum and you acquire a greater final speed.

8.21. **IDENTIFY:** Apply conservation of momentum to the system of the two pucks.

SET UP: Let $+x$ be to the right.

EXECUTE: **(a)** $P_{1x} = P_{2x}$ says $(0.250\text{ kg})v_{A1} = (0.250\text{ kg})(-0.120\text{ m/s}) + (0.350\text{ kg})(0.650\text{ m/s})$ and $v_{A1} = 0.790\text{ m/s}$.

(b) $K_1 = \frac{1}{2}(0.250\text{ kg})(0.790\text{ m/s})^2 = 0.0780\text{ J}$.

$K_2 = \frac{1}{2}(0.250\text{ kg})(0.120\text{ m/s})^2 + \frac{1}{2}(0.350\text{ kg})(0.650\text{ m/s})^2 = 0.0757\text{ J}$ and $\Delta K = K_2 - K_1 = -0.0023\text{ J}$.

EVALUATE: The total momentum of the system is conserved but the total kinetic energy decreases.

8.22. **IDENTIFY:** Since road friction is neglected, there is no net external force on the system of the two cars and the total momentum of the system is conserved. For each object, $K = \frac{1}{2}mv^2$.

SET UP: Let A be the 1750 kg car and B be the 1450 kg car. Let $+x$ be to the right, so $v_{A1x} = +1.50\text{ m/s}$, $v_{B1x} = -1.10\text{ m/s}$, and $v_{A2x} = +0.250\text{ m/s}$. Solve for v_{B2x}.

EXECUTE: **(a)** $P_{1x} = P_{2x}$. $m_A v_{A1x} + m_B v_{B1x} = m_A v_{A2x} + m_B v_{B2x}$. $v_{B2x} = \dfrac{m_A v_{A1x} + m_B v_{B1x} - m_A v_{A2x}}{m_B}$.

$$v_{B2x} = \frac{(1750\text{ kg})(1.50\text{ m/s}) + (1450\text{ kg})(-1.10\text{ m/s}) - (1750\text{ kg})(0.250\text{ m/s})}{1450\text{ kg}} = 0.409\text{ m/s}.$$

After the collision the lighter car is moving to the right with a speed of 0.409 m/s.

(b) $K_1 = \frac{1}{2}m_A v_{A1}^2 + \frac{1}{2}m_B v_{B1}^2 = \frac{1}{2}(1750\text{ kg})(1.50\text{ m/s})^2 + \frac{1}{2}(1450\text{ kg})(1.10\text{ m/s})^2 = 2846\text{ J}$.

$$K_2 = \frac{1}{2}m_A v_{A2}^2 + \frac{1}{2}m_B v_{B2}^2 = \frac{1}{2}(1750\text{ kg})(0.250\text{ m/s})^2 + \frac{1}{2}(1450\text{ kg})(0.409\text{ m/s})^2 = 176\text{ J}.$$

The change in kinetic energy is $\Delta K = K_2 - K_1 = 176\text{ J} - 2846\text{ J} = -2670\text{ J}$.

EVALUATE: The total momentum of the system is constant because there is no net external force during the collision. The kinetic energy of the system decreases because of negative work done by the forces the cars exert on each other during the collision.

© Copyright 2012 Pearson Education, Inc. All rights reserved. This material is protected under all copyright laws as they currently exist. No portion of this material may be reproduced, in any form or by any means, without permission in writing from the publisher.

8.23.

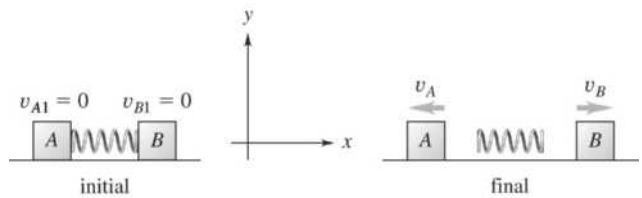

Figure 8.23

IDENTIFY: The momentum and the mechanical energy of the system are both conserved. The mechanical energy consists of the kinetic energy of the masses and the elastic potential energy of the spring. The potential energy stored in the spring is transformed into the kinetic energy of the two masses.
SET UP: Let the system be the two masses and the spring. The system is sketched in Figure 8.23, in its initial and final situations. Use coordinates where $+x$ is to the right. Call the masses A and B.

EXECUTE: $P_{1x} = P_{2x}$ so $0 = (1.50\text{ kg})(-v_A) + (1.50\text{ kg})(v_B)$ and, since the masses are equal, $v_A = v_B$. Energy conservation says the potential energy originally stored in the spring is all converted into kinetic energy of the masses, so $\frac{1}{2}kx_1^2 = \frac{1}{2}mv_A^2 + \frac{1}{2}mv_B^2$. Since $v_A = v_B$, this equation gives

$$v_A = x_1\sqrt{\frac{k}{2m}} = (0.200\text{ m})\sqrt{\frac{175\text{ N/m}}{2(1.50\text{ kg})}} = 1.53\text{ m/s}.$$

EVALUATE: If the objects have different masses they will end up with different speeds. The lighter one will have the greater speed, since they end up with equal magnitudes of momentum.

8.24.

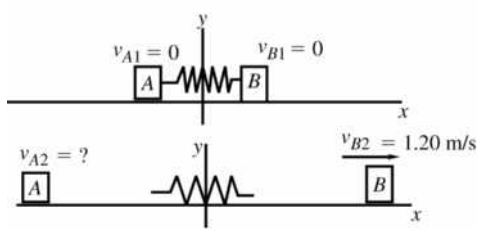

Figure 8.24

IDENTIFY: In part (a) no horizontal force implies P_x is constant. In part (b) use the energy expression, Eq. 7.14, to find the potential energy initially in the spring.
SET UP: Initially both blocks are at rest.

EXECUTE: **(a)** $m_A v_{A1x} + m_B v_{B1x} = m_A v_{A2x} + m_B v_{B2x}$

$$0 = m_A v_{A2x} + m_B v_{B2x}$$

$$v_{A2x} = -\left(\frac{m_B}{m_A}\right)v_{B2x} = -\left(\frac{3.00\text{ kg}}{1.00\text{ kg}}\right)(+1.20\text{ m/s}) = -3.60\text{ m/s}$$

Block A has a final speed of 3.60 m/s, and moves off in the opposite direction to B.
(b) Use energy conservation: $K_1 + U_1 + W_{\text{other}} = K_2 + U_2$.
Only the spring force does work so $W_{\text{other}} = 0$ and $U = U_{\text{el}}$.
$K_1 = 0$ (the blocks initially are at rest)
$U_2 = 0$ (no potential energy is left in the spring)

$$K_2 = \tfrac{1}{2}m_A v_{A2}^2 + \tfrac{1}{2}m_B v_{B2}^2 = \tfrac{1}{2}(1.00\text{ kg})(3.60\text{ m/s})^2 + \tfrac{1}{2}(3.00\text{ kg})(1.20\text{ m/s})^2 = 8.64\text{ J}$$

$U_1 = U_{1,\text{el}}$ the potential energy stored in the compressed spring.
Thus $U_{1,\text{el}} = K_2 = 8.64$ J

© Copyright 2012 Pearson Education, Inc. All rights reserved. This material is protected under all copyright laws as they currently exist. No portion of this material may be reproduced, in any form or by any means, without permission in writing from the publisher.

EVALUATE: The blocks have equal and opposite momenta as they move apart, since the total momentum is zero. The kinetic energy of each block is positive and doesn't depend on the direction of the block's velocity, just on its magnitude.

8.25. **IDENTIFY:** Since friction at the pond surface is neglected, there is no net external horizontal force and the horizontal component of the momentum of the system of hunter plus bullet is conserved. Both objects are initially at rest, so the initial momentum of the system is zero. Gravity and the normal force exerted by the ice together produce a net vertical force while the rifle is firing, so the vertical component of momentum is not conserved.

SET UP: Let object A be the hunter and object B be the bullet. Let $+x$ be the direction of the horizontal component of velocity of the bullet. Solve for v_{A2x}.

EXECUTE: **(a)** $v_{B2x} = +965$ m/s. $P_{1x} = P_{2x} = 0$. $0 = m_A v_{A2x} + m_B v_{B2x}$ and

$$v_{A2x} = -\frac{m_B}{m_A} v_{B2x} = -\left(\frac{4.20\times10^{-3}\text{ kg}}{72.5\text{ kg}}\right)(965\text{ m/s}) = -0.0559\text{ m/s}.$$

(b) $v_{B2x} = v_{B2}\cos\theta = (965\text{ m/s})\cos 56.0° = 540$ m/s. $v_{A2x} = -\left(\frac{4.20\times10^{-3}\text{ kg}}{72.5\text{ kg}}\right)(540\text{ m/s}) = -0.0313$ m/s.

EVALUATE: The mass of the bullet is much less than the mass of the hunter, so the final mass of the hunter plus gun is still 72.5 kg, to three significant figures. Since the hunter has much larger mass, his final speed is much less than the speed of the bullet.

8.26. **IDENTIFY:** Assume the nucleus is initially at rest. $K = \frac{1}{2}mv^2$.

SET UP: Let $+x$ be to the right. $v_{A2x} = -v_A$ and $v_{B2x} = +v_B$.

EXECUTE: **(a)** $P_{2x} = P_{1x} = 0$ gives $m_A v_{A2x} + m_B v_{B2x} = 0$. $v_B = \left(\frac{m_A}{m_B}\right)v_A$.

(b) $\frac{K_A}{K_B} = \frac{\frac{1}{2}m_A v_A^2}{\frac{1}{2}m_B v_B^2} = \frac{m_A v_A^2}{m_B(m_A v_A/m_B)^2} = \frac{m_B}{m_A}$.

EVALUATE: The lighter fragment has the greater kinetic energy.

8.27.

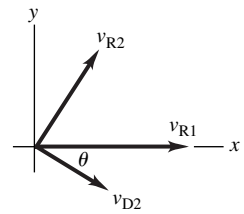

Figure 8.27

IDENTIFY: Each horizontal component of momentum is conserved. $K = \frac{1}{2}mv^2$.

SET UP: Let $+x$ be the direction of Rebecca's initial velocity and let the $+y$ axis make an angle of $36.9°$ with respect to the direction of her final velocity. $v_{D1x} = v_{D1y} = 0$. $v_{R1x} = 13.0$ m/s; $v_{R1y} = 0$. $v_{R2x} = (8.00\text{ m/s})\cos 53.1° = 4.80$ m/s; $v_{R2y} = (8.00\text{ m/s})\sin 53.1° = 6.40$ m/s. Solve for v_{D2x} and v_{D2y}.

EXECUTE: **(a)** $P_{1x} = P_{2x}$ gives $m_R v_{R1x} = m_R v_{R2x} + m_D v_{D2x}$.

$$v_{D2x} = \frac{m_R(v_{R1x} - v_{R2x})}{m_D} = \frac{(45.0\text{ kg})(13.0\text{ m/s} - 4.80\text{ m/s})}{65.0\text{ kg}} = 5.68\text{ m/s}.$$

$P_{1y} = P_{2y}$ gives $0 = m_R v_{R2y} + m_D v_{D2y}$. $v_{D2y} = -\frac{m_R}{m_D}v_{R2y} = -\left(\frac{45.0\text{ kg}}{65.0\text{ kg}}\right)(6.40\text{ m/s}) = -4.43$ m/s.

The directions of $\vec{v}_{R1}$, $\vec{v}_{R2}$ and $\vec{v}_{D2}$ are sketched in Figure 8.27. $\tan\theta = \left|\frac{v_{D2y}}{v_{D2x}}\right| = \frac{4.43\text{ m/s}}{5.68\text{ m/s}}$ and $\theta = 38.0°$. $v_D = \sqrt{v_{D2x}^2 + v_{D2y}^2} = 7.20$ m/s.

(b) $K_1 = \frac{1}{2}m_R v_{R1}^2 = \frac{1}{2}(45.0\text{ kg})(13.0\text{ m/s})^2 = 3.80\times10^3$ J.

$K_2 = \frac{1}{2}m_R v_{R2}^2 + \frac{1}{2}m_D v_{D2}^2 = \frac{1}{2}(45.0\text{ kg})(8.00\text{ m/s})^2 + \frac{1}{2}(65.0\text{ kg})(7.20\text{ m/s})^2 = 3.12\times10^3$ J.

$\Delta K = K_2 - K_1 = -680$ J.

EVALUATE: Each component of momentum is separately conserved. The kinetic energy of the system decreases.

© Copyright 2012 Pearson Education, Inc. All rights reserved. This material is protected under all copyright laws as they currently exist. No portion of this material may be reproduced, in any form or by any means, without permission in writing from the publisher.

8.28. **IDENTIFY** and **SET UP:** Let the $+x$-direction be horizontal, along the direction the rock is thrown. There is no net horizontal force, so P_x is constant. Let object A be you and object B be the rock.

EXECUTE: $0 = -m_A v_A + m_B v_B \cos 35.0°$

$$v_A = \frac{m_B v_B \cos 35.0°}{m_A} = 2.11 \text{ m/s}$$

EVALUATE: P_y is not conserved because there is a net external force in the vertical direction; as you throw the rock the normal force exerted on you by the ice is larger than the total weight of the system.

8.29. **IDENTIFY:** The horizontal component of the momentum of the system of the rain and freight car is conserved.

SET UP: Let $+x$ be the direction the car is moving initially. Before it lands in the car the rain has no momentum along the x-axis.

EXECUTE: **(a)** $P_{1x} = P_{2x}$ gives $(24{,}000 \text{ kg})(4.00 \text{ m/s}) = (27{,}000 \text{ kg})v_{2x}$ and $v_{2x} = 3.56$ m/s.

(b) After it lands in the car the water must gain horizontal momentum, so the car loses horizontal momentum.

EVALUATE: The vertical component of the momentum is not conserved, because of the vertical external force exerted by the track on the train.

8.30. **IDENTIFY:** There is no net external force on the system of astronaut plus canister, so the momentum of the system is conserved.

SET UP: Let object A be the astronaut and object B be the canister. Assume the astronaut is initially at rest. After the collision she must be moving in the same direction as the canister. Let $+x$ be the direction in which the canister is traveling initially, so $v_{A1x} = 0$, $v_{A2x} = +2.40$ m/s, $v_{B1x} = +3.50$ m/s, and $v_{B2x} = +1.20$ m/s. Solve for m_B.

EXECUTE: $P_{1x} = P_{2x}$. $m_A v_{A1x} + m_B v_{B1x} = m_A v_{A2x} + m_B v_{B2x}$.

$$m_B = \frac{m_A(v_{A2x} - v_{A1x})}{v_{B1x} - v_{B2x}} = \frac{(78.4 \text{ kg})(2.40 \text{ m/s} - 0)}{3.50 \text{ m/s} - 1.20 \text{ m/s}} = 81.8 \text{ kg}.$$

EVALUATE: She must exert a force on the canister in the $-x$-direction to reduce its velocity component in the $+x$-direction. By Newton's third law, the canister exerts a force on her that is in the $+x$-direction and she gains velocity in that direction.

8.31.

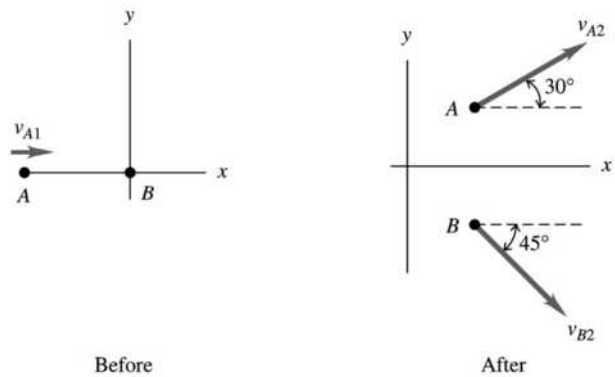

Figure 8.31

IDENTIFY: The x and y components of the momentum of the system of the two asteroids are separately conserved.

SET UP: The before and after diagrams are given in Figure 8.31 and the choice of coordinates is indicated. Each asteroid has mass m.

EXECUTE: **(a)** $P_{1x} = P_{2x}$ gives $mv_{A1} = mv_{A2}\cos 30.0° + mv_{B2}\cos 45.0°$. $40.0 \text{ m/s} = 0.866v_{A2} + 0.707v_{B2}$ and $0.707v_{B2} = 40.0 \text{ m/s} - 0.866v_{A2}$.

$$P_{2y} = P_{2y} \text{ gives } 0 = mv_{A2}\sin 30.0° - mv_{B2}\sin 45.0° \text{ and } 0.500v_{A2} = 0.707v_{B2}.$$

Combining these two equations gives $0.500v_{A2} = 40.0 \text{ m/s} - 0.866v_{A2}$ and $v_{A2} = 29.3$ m/s. Then

$$v_{B2} = \left(\frac{0.500}{0.707}\right)(29.3 \text{ m/s}) = 20.7 \text{ m/s}.$$

© Copyright 2012 Pearson Education, Inc. All rights reserved. This material is protected under all copyright laws as they currently exist. No portion of this material may be reproduced, in any form or by any means, without permission in writing from the publisher.

(b) $K_1 = \frac{1}{2}mv_{A1}^2$. $K_2 = \frac{1}{2}mv_{A2}^2 + \frac{1}{2}mv_{B2}^2$. $\dfrac{K_2}{K_1} = \dfrac{v_{A2}^2 + v_{B2}^2}{v_{A1}^2} = \dfrac{(29.3\text{ m/s})^2 + (20.7\text{ m/s})^2}{(40.0\text{ m/s})^2} = 0.804.$

$$\frac{\Delta K}{K_1} = \frac{K_2 - K_1}{K_1} = \frac{K_2}{K_1} - 1 = -0.196.$$

19.6% of the original kinetic energy is dissipated during the collision.

EVALUATE: We could use any directions we wish for the x and y coordinate directions, but the particular choice we have made is especially convenient.

8.32. **IDENTIFY:** There is no net external force on the system of the two skaters and the momentum of the system is conserved.

SET UP: Let object A be the skater with mass 70.0 kg and object B be the skater with mass 65.0 kg. Let $+x$ be to the right, so $v_{A1x} = +2.00$ m/s and $v_{B1x} = -2.50$ m/s. After the collision the two objects are combined and move with velocity $\vec{v}_2$. Solve for v_{2x}.

EXECUTE: $P_{1x} = P_{2x}$. $m_A v_{A1x} + m_B v_{B1x} = (m_A + m_B)v_{2x}$.

$$v_{2x} = \frac{m_A v_{A1x} + m_B v_{B1x}}{m_A + m_B} = \frac{(70.0\text{ kg})(2.00\text{ m/s}) + (65.0\text{ kg})(-2.50\text{ m/s})}{70.0\text{ kg} + 65.0\text{ kg}} = -0.167\text{ m/s}.$$

The two skaters move to the left at 0.167 m/s.

EVALUATE: There is a large decrease in kinetic energy.

8.33. **IDENTIFY:** Since drag effects are neglected there is no net external force on the system of two fish and the momentum of the system is conserved. The mechanical energy equals the kinetic energy, which is $K = \frac{1}{2}mv^2$ for each object.

SET UP: Let object A be the 15.0 kg fish and B be the 4.50 kg fish. Let $+x$ be the direction the large fish is moving initially, so $v_{A1x} = 1.10$ m/s and $v_{B1x} = 0$. After the collision the two objects are combined and move with velocity $\vec{v}_2$. Solve for v_{2x}.

EXECUTE: **(a)** $P_{1x} = P_{2x}$. $m_A v_{A1x} + m_B v_{B1x} = (m_A + m_B)v_{2x}$.

$$v_{2x} = \frac{m_A v_{A1x} + m_B v_{B1x}}{m_A + m_B} = \frac{(15.0\text{ kg})(1.10\text{ m/s}) + 0}{15.0\text{ kg} + 4.50\text{ kg}} = 0.846\text{ m/s}.$$

(b) $K_1 = \frac{1}{2}m_A v_{A1}^2 + \frac{1}{2}m_B v_{B1}^2 = \frac{1}{2}(15.0\text{ kg})(1.10\text{ m/s})^2 = 9.08\text{ J}.$

$K_2 = \frac{1}{2}(m_A + m_B)v_2^2 = \frac{1}{2}(19.5\text{ kg})(0.846\text{ m/s})^2 = 6.98\text{ J}.$

$\Delta K = K_2 - K_1 = -2.10$ J . 2.10 J of mechanical energy is dissipated.

EVALUATE: The total kinetic energy always decreases in a collision where the two objects become combined.

© Copyright 2012 Pearson Education, Inc. All rights reserved. This material is protected under all copyright laws as they currently exist. No portion of this material may be reproduced, in any form or by any means, without permission in writing from the publisher.

8.34. **IDENTIFY:** There is no net external force on the system of the two otters and the momentum of the system is conserved. The mechanical energy equals the kinetic energy, which is $K = \frac{1}{2}mv^2$ for each object.

SET UP: Let A be the 7.50 kg otter and B be the 5.75 kg otter. After the collision their combined velocity is $\vec{v}_2$. Let $+x$ be to the right, so $v_{A1x} = -5.00$ m/s and $v_{B1x} = +6.00$ m/s. Solve for v_{2x}.

EXECUTE: **(a)** $P_{1x} = P_{2x}$. $m_A v_{A1x} + m_B v_{B1x} = (m_A + m_B)v_{2x}$.

$$v_{2x} = \frac{m_A v_{A1x} + m_B v_{B1x}}{m_A + m_B} = \frac{(7.50\text{ kg})(-5.00\text{ m/s}) + (5.75\text{ kg})(+6.00\text{ m/s})}{7.50\text{ kg} + 5.75\text{ kg}} = -0.226\text{ m/s}.$$

(b) $K_1 = \frac{1}{2}m_A v_{A1}^2 + \frac{1}{2}m_B v_{B1}^2 = \frac{1}{2}(7.50\text{ kg})(5.00\text{ m/s})^2 + \frac{1}{2}(5.75\text{ kg})(6.00\text{ m/s})^2 = 197.2\text{ J}.$

$K_2 = \frac{1}{2}(m_A + m_B)v_2^2 = \frac{1}{2}(13.25\text{ kg})(0.226\text{ m/s})^2 = 0.338\text{ J}.$

$\Delta K = K_2 - K_1 = -197$ J. 197 J of mechanical energy is dissipated.

EVALUATE: The total kinetic energy always decreases in a collision where the two objects become combined.

8.35. **IDENTIFY:** Treat the comet and probe as an isolated system for which momentum is conserved.

SET UP: In part (a) let object A be the probe and object B be the comet. Let $-x$ be the direction the probe is traveling just before the collision. After the collision the combined object moves with speed v_2. The change in velocity is $\Delta v = v_{2x} - v_{B1x}$. In part (a) the impact speed of 37,000 km/h is the speed of the probe relative to the comet just before impact: $v_{A1x} - v_{B1x} = -37{,}000$ km/h. In part (b) let object A be the comet and object B be the earth. Let $-x$ be the direction the comet is traveling just before the collision. The impact speed is 40,000 km/h, so $v_{A1x} - v_{B1x} = -40{,}000$ km/h.

EXECUTE: **(a)** $P_{1x} = P_{2x}$. $v_{2x} = \dfrac{m_A v_{A1x} + m_B v_{B1x}}{m_A + m_B}$.

$$\Delta v = v_{2x} - v_{B1x} = \left(\frac{m_A}{m_A + m_B}\right)v_{A1x} + \left(\frac{m_B - m_A - m_B}{m_A + m_B}\right)v_{B1x} = \left(\frac{m_A}{m_A + m_B}\right)(v_{A1x} - v_{B1x}).$$

$$\Delta v = \left(\frac{372\text{ kg}}{372\text{ kg} + 0.10\times10^{14}\text{ kg}}\right)(-37{,}000\text{ km/h}) = -1.4\times10^{-6}\text{ km/h}.$$

The speed of the comet decreased by 1.4×10^{-6} km/h. This change is not noticeable.

(b) $\Delta v = \left(\dfrac{0.10\times10^{14}\text{ kg}}{0.10\times10^{14}\text{ kg} + 5.97\times10^{24}\text{ kg}}\right)(-40{,}000\text{ km/h}) = -6.7\times10^{-8}$ km/h. The speed of the earth would change by 6.7×10^{-8} km/h. This change is not noticeable.

EVALUATE: $v_{A1x} - v_{B1x}$ is the velocity of the projectile (probe or comet) relative to the target (comet or earth). The expression for Δv can be derived directly by applying momentum conservation in coordinates in which the target is initially at rest.

8.36. **IDENTIFY:** The forces the two vehicles exert on each other during the collision are much larger than the horizontal forces exerted by the road, and it is a good approximation to assume momentum conservation.

SET UP: Let $+x$ be eastward. After the collision two vehicles move with a common velocity $\vec{v}_2$.

EXECUTE: **(a)** $P_{1x} = P_{2x}$ gives $m_{\text{SC}}v_{\text{SC}x} + m_{\text{T}}v_{\text{T}x} = (m_{\text{SC}} + m_{\text{T}})v_{2x}$.

$$v_{2x} = \frac{m_{\text{SC}}v_{\text{SC}x} + m_{\text{T}}v_{\text{T}x}}{m_{\text{SC}} + m_{\text{T}}} = \frac{(1050\text{ kg})(-15.0\text{ m/s}) + (6320\text{ kg})(+10.0\text{ m/s})}{1050\text{ kg} + 6320\text{ kg}} = 6.44\text{ m/s}.$$

The final velocity is 6.44 m/s, eastward.

(b) $P_{1x} = P_{2x} = 0$ gives $m_{\text{SC}}v_{\text{SC}x} + m_{\text{T}}v_{\text{T}x} = 0$. $v_{\text{T}x} = -\left(\dfrac{m_{\text{SC}}}{m_{\text{T}}}\right)v_{\text{SC}x} = -\left(\dfrac{1050\text{ kg}}{6320\text{ kg}}\right)(-15.0\text{ m/s}) = 2.50\text{ m/s}.$

The truck would need to have initial speed 2.50 m/s.

(c) part (a): $\Delta K = \frac{1}{2}(7370\text{ kg})(6.44\text{ m/s})^2 - \frac{1}{2}(1050\text{ kg})(15.0\text{ m/s})^2 - \frac{1}{2}(6320\text{ kg})(10.0\text{ m/s})^2 = -2.81\times10^5$ J

© Copyright 2012 Pearson Education, Inc. All rights reserved. This material is protected under all copyright laws as they currently exist. No portion of this material may be reproduced, in any form or by any means, without permission in writing from the publisher.

part (b): $\Delta K = 0 - \frac{1}{2}(1050\text{ kg})(15.0\text{ m/s})^2 - \frac{1}{2}(6320\text{ kg})(2.50\text{ m/s})^2 = -1.38\times10^5\text{ J}$. The change in kinetic energy has the greater magnitude in part (a).

EVALUATE: In part (a) the eastward momentum of the truck has a greater magnitude than the westward momentum of the car and the wreckage moves eastward after the collision. In part (b) the two vehicles have equal magnitudes of momentum, the total momentum of the system is zero and the wreckage is at rest after the collision.

8.37. **IDENTIFY:** The forces the two players exert on each other during the collision are much larger than the horizontal forces exerted by the slippery ground and it is a good approximation to assume momentum conservation. Each component of momentum is separately conserved.

SET UP: Let $+x$ be east and $+y$ be north. After the collision the two players have velocity $\vec{v}_2$. Let the linebacker be object A and the halfback be object B, so $v_{A1x} = 0$, $v_{A1y} = 8.8\text{ m/s}$, $v_{B1x} = 7.2\text{ m/s}$ and $v_{B1y} = 0$. Solve for v_{2x} and v_{2y}.

EXECUTE: $P_{1x} = P_{2x}$ gives $m_A v_{A1x} + m_B v_{B1x} = (m_A + m_B)v_{2x}$.

$$v_{2x} = \frac{m_A v_{A1x} + m_B v_{B1x}}{m_A + m_B} = \frac{(85\text{ kg})(7.2\text{ m/s})}{110\text{ kg} + 85\text{ kg}} = 3.14\text{ m/s}.$$

$P_{1y} = P_{2y}$ gives $m_A v_{A1y} + m_B v_{B1y} = (m_A + m_B)v_{2y}$.

$$v_{2y} = \frac{m_A v_{A1y} + m_B v_{B1y}}{m_A + m_B} = \frac{(110\text{ kg})(8.8\text{ m/s})}{110\text{ kg} + 85\text{ kg}} = 4.96\text{ m/s}.$$

$v = \sqrt{v_{2x}^2 + v_{2y}^2} = 5.9\text{ m/s}$.

$$\tan\theta = \frac{v_{2y}}{v_{2x}} = \frac{4.96\text{ m/s}}{3.14\text{ m/s}} \text{ and } \theta = 58°.$$

The players move with a speed of 5.9 m/s and in a direction $58°$ north of east.

EVALUATE: Each component of momentum is separately conserved.

8.38.

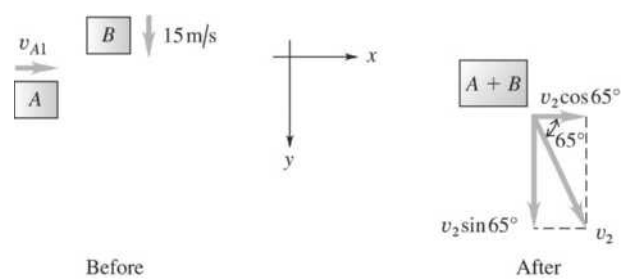

Figure 8.38

IDENTIFY: The momentum is conserved during the collision. Since the motions involved are in two dimensions, we must consider the components separately.

SET UP: Use coordinates where $+x$ is east and $+y$ is south. The system of two cars before and after the collision is sketched in Figure 8.38. Neglect friction from the road during the collision. The enmeshed cars have a total mass of $2000\text{ kg} + 1500\text{ kg} = 3500\text{ kg}$. Momentum conservation tells us that $P_{1x} = P_{2x}$ and $P_{1y} = P_{2y}$.

EXECUTE: There are no external horizontal forces during the collision, so $P_{1x} = P_{2x}$ and $P_{1y} = P_{2y}$.

(a) $P_{1x} = P_{2x}$ gives $(1500\text{ kg})(15\text{ m/s}) = (3500\text{ kg})v_2\sin 65°$ and $v_2 = 7.1\text{ m/s}$.

(b) $P_{1y} = P_{2y}$ gives $(2000\text{ kg})v_{A1} = (3500\text{ kg})v_2\cos 65°$. And then using $v_2 = 7.1\text{ m/s}$, we have $v_{A1} = 5.2\text{ m/s}$.

EVALUATE: Momentum is a vector so we must treat each component separately.

© Copyright 2012 Pearson Education, Inc. All rights reserved. This material is protected under all copyright laws as they currently exist. No portion of this material may be reproduced, in any form or by any means, without permission in writing from the publisher.

8.39. **IDENTIFY:** Neglect external forces during the collision. Then the momentum of the system of the two cars is conserved.

SET UP: $m_S = 1200$ kg, $m_L = 3000$ kg. The small car has velocity v_S and the large car has velocity v_L.

EXECUTE: **(a)** The total momentum of the system is conserved, so the momentum lost by one car equals the momentum gained by the other car. They have the same magnitude of change in momentum. Since $\vec{p} = m\vec{v}$ and $\Delta\vec{p}$ is the same, the car with the smaller mass has a greater change in velocity.

(b) $m_S \Delta v_S = m_L \Delta v_L$ and $\Delta v_S = \left(\dfrac{m_L}{m_S}\right)\Delta v_L = \left(\dfrac{3000\text{ kg}}{1200\text{ kg}}\right)\Delta v = 2.50\Delta v.$

(c) The acceleration of the small car is greater, since it has a greater change in velocity during the collision. The large acceleration means a large force on the occupants of the small car and they would sustain greater injuries.

EVALUATE: Each car exerts the same magnitude of force on the other car but the force on the compact has a greater effect on its velocity since its mass is less.

8.40.

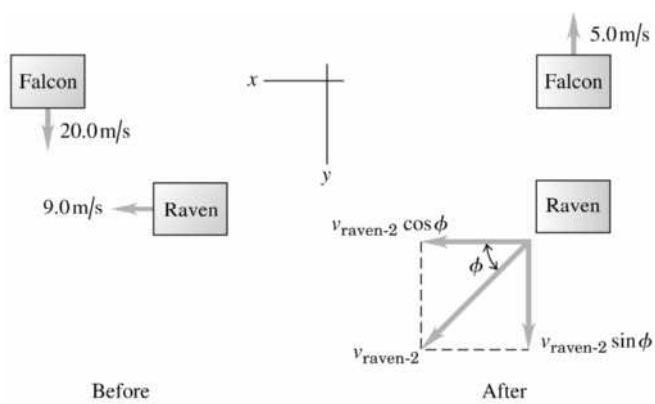

Figure 8.40

IDENTIFY: The collision forces are large so gravity can be neglected during the collision. Therefore, the horizontal and vertical components of the momentum of the system of the two birds are conserved.

SET UP: The system before and after the collision is sketched in Figure 8.40. Use the coordinates shown.

EXECUTE: **(a)** There is no external force on the system so $P_{1x} = P_{2x}$ and $P_{1y} = P_{2y}$.

$P_{1x} = P_{2x}$ gives $(1.5\text{ kg})(9.0\text{ m/s}) = (1.5\text{ kg})v_{\text{raven-2}}\cos\phi$ and $v_{\text{raven-2}}\cos\phi = 9.0$ m/s.

$P_{1y} = P_{2y}$ gives $(0.600\text{ kg})(20.0\text{ m/s}) = (0.600\text{ kg})(-5.0\text{ m/s}) + (1.5\text{ kg})v_{\text{raven-2}}\sin\phi$ and $v_{\text{raven-2}}\sin\phi = 10.0$ m/s.

Combining these two equations gives $\tan\phi = \dfrac{10.0\text{ m/s}}{9.0\text{ m/s}}$ and $\phi = 48°$.

(b) $v_{\text{raven-2}} = 13.5$ m/s

EVALUATE: Due to its large initial speed the lighter falcon was able to produce a large change in the raven's direction of motion.

8.41. **IDENTIFY:** Since friction forces from the road are ignored, the x and y components of momentum are conserved.

SET UP: Let object A be the subcompact and object B be the truck. After the collision the two objects move together with velocity $\vec{v}_2$. Use the x and y coordinates given in the problem. $v_{A1y} = v_{B1x} = 0$.

$v_{2x} = (16.0\text{ m/s})\sin 24.0° = 6.5$ m/s; $v_{2y} = (16.0\text{ m/s})\cos 24.0° = 14.6$ m/s.

EXECUTE: $P_{1x} = P_{2x}$ gives $m_A v_{A1x} = (m_A + m_B)v_{2x}$.

$$v_{A1x} = \left(\frac{m_A + m_B}{m_A}\right)v_{2x} = \left(\frac{950\text{ kg} + 1900\text{ kg}}{950\text{ kg}}\right)(6.5\text{ m/s}) = 19.5\text{ m/s}.$$

© Copyright 2012 Pearson Education, Inc. All rights reserved. This material is protected under all copyright laws as they currently exist. No portion of this material may be reproduced, in any form or by any means, without permission in writing from the publisher.

$P_{1y} = P_{2y}$ gives $m_A v_{B1y} = (m_A + m_B)v_{2y}$.

$$v_{B1y} = \left(\frac{m_A + m_B}{m_A}\right)v_{2y} = \left(\frac{950\text{ kg} + 1900\text{ kg}}{1900\text{ kg}}\right)(14.6\text{ m/s}) = 21.9\text{ m/s}.$$

Before the collision the subcompact car has speed 19.5 m/s and the truck has speed 21.9 m/s.

EVALUATE: Each component of momentum is independently conserved.

8.42.

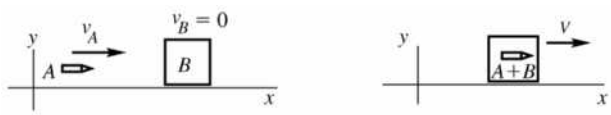

Figure 8.42a

IDENTIFY: Apply conservation of momentum to the collision. Apply conservation of energy to the motion of the block after the collision.

SET UP: Conservation of momentum applied to the collision between the bullet and the block: Let object A be the bullet and object B be the block. Let v_A be the speed of the bullet before the collision and let V be the speed of the block with the bullet inside just after the collision.

P_x is constant gives $m_A v_A = (m_A + m_B)V$.

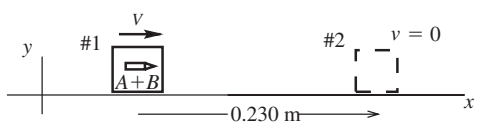

Figure 8.42b

Conservation of energy applied to the motion of the block after the collision:

$K_1 + U_1 + W_{\text{other}} = K_2 + U_2$

EXECUTE: Work is done by friction so $W_{\text{other}} = W_f = (f_k \cos\phi)s = -f_k s = -\mu_k mgs$

$U_1 = U_2 = 0$ (no work done by gravity)

$K_1 = \frac{1}{2}mV^2$; $K_2 = 0$ (block has come to rest)

Thus $\frac{1}{2}mV^2 - \mu_k mgs = 0$

$V = \sqrt{2\mu_k gs} = \sqrt{2(0.20)(9.80\text{ m/s}^2)(0.230\text{ m})} = 0.9495\text{ m/s}$

Use this in the conservation of momentum equation

$$v_A = \left(\frac{m_A + m_B}{m_A}\right)V = \left(\frac{5.00\times10^{-3}\text{ kg} + 1.20\text{ kg}}{5.00\times10^{-3}\text{ kg}}\right)(0.9495\text{ m/s}) = 229\text{ m/s}$$

EVALUATE: When we apply conservation of momentum to the collision we are ignoring the impulse of the friction force exerted by the surface during the collision. This is reasonable since this force is much smaller than the forces the bullet and block exert on each other during the collision. This force does work as the block moves after the collision, and takes away all the kinetic energy.

8.43. **IDENTIFY:** Apply conservation of momentum to the collision and conservation of energy to the motion after the collision. After the collision the kinetic energy of the combined object is converted to gravitational potential energy.

SET UP: Immediately after the collision the combined object has speed V. Let h be the vertical height through which the pendulum rises.

EXECUTE: **(a)** Conservation of momentum applied to the collision gives

$(12.0\times10^{-3}\text{ kg})(380\text{ m/s}) = (6.00\text{ kg} + 12.0\times10^{-3}\text{ kg})V$ and $V = 0.758\text{ m/s}$.

© Copyright 2012 Pearson Education, Inc. All rights reserved. This material is protected under all copyright laws as they currently exist. No portion of this material may be reproduced, in any form or by any means, without permission in writing from the publisher.

Conservation of energy applied to the motion after the collision gives $\frac{1}{2}m_{\text{tot}}V^2 = m_{\text{tot}}gh$ and

$$h = \frac{V^2}{2g} = \frac{(0.758\text{ m/s})^2}{2(9.80\text{ m/s}^2)} = 0.0293\text{ m} = 2.93\text{ cm}.$$

(b) $K = \frac{1}{2}m_{\text{b}}v_{\text{b}}^2 = \frac{1}{2}(12.0\times10^{-3}\text{ kg})(380\text{ m/s})^2 = 866\text{ J}.$

(c) $K = \frac{1}{2}m_{\text{tot}}V^2 = \frac{1}{2}(6.00\text{ kg} + 12.0\times10^{-3}\text{ kg})(0.758\text{ m/s})^2 = 1.73\text{ J}.$

EVALUATE: Most of the initial kinetic energy of the bullet is dissipated in the collision.

8.44. **IDENTIFY:** During the collision, momentum is conserved. After the collision, mechanical energy is conserved.

SET UP: The collision occurs over a short time interval and the block moves very little during the collision, so the spring force during the collision can be neglected. Use coordinates where $+x$ is to the right. During the collision, momentum conservation gives $P_{1x} = P_{2x}$. After the collision, $\frac{1}{2}mv^2 = \frac{1}{2}kx^2$.

EXECUTE: *Collision*: There is no external horizontal force during the collision and $P_{1x} = P_{2x}$, so $(3.00\text{ kg})(8.00\text{ m/s}) = (15.0\text{ kg})v_{\text{block, 2}} - (3.00\text{ kg})(2.00\text{ m/s})$ and $v_{\text{block, 2}} = 2.00\text{ m/s}$.

Motion after the collision: When the spring has been compressed the maximum amount, all the initial kinetic energy of the block has been converted into potential energy $\frac{1}{2}kx^2$ that is stored in the compressed spring. Conservation of energy gives $\frac{1}{2}(15.0\text{ kg})(2.00\text{ m/s})^2 = \frac{1}{2}(500.0\text{ kg})x^2$, so $x = 0.346\text{ m}$.

EVALUATE: We cannot say that the momentum was converted to potential energy, because momentum and energy are different types of quantities.

8.45.

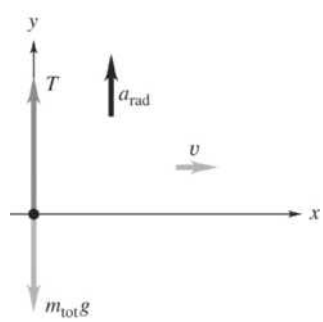

Figure 8.45

IDENTIFY: The missile gives momentum to the ornament causing it to swing in a circular arc and thereby be accelerated toward the center of the circle.

SET UP: After the collision the ornament moves in an arc of a circle and has acceleration $a_{\text{rad}} = \frac{v^2}{r}$.

During the collision, momentum is conserved, so $P_{1x} = P_{2x}$. The free-body diagram for the ornament plus missile is given in Figure 8.45. Take $+y$ to be upward, since that is the direction of the acceleration. Take the $+x$ direction to be the initial direction of motion of the missile.

EXECUTE: Apply conservation of momentum to the collision. Using $P_{1x} = P_{2x}$, we get $(3.00\text{ kg})(12.0\text{ m/s}) = (8.00\text{ kg})V$, which gives $V = 4.50\text{ m/s}$, the speed of the ornament immediately after the collision. Then $\Sigma F_y = ma_y$ gives $T - m_{\text{tot}}g = m_{\text{tot}}\frac{v^2}{r}$. Solving for T gives

$$T = m_{\text{tot}}\left(g + \frac{v^2}{r}\right) = (8.00\text{ kg})\left(9.80\text{ m/s}^2 + \frac{(4.50\text{ m/s})^2}{1.50\text{ m}}\right) = 186\text{ N}.$$

EVALUATE: We cannot use energy conservation during the collision because it is an inelastic collision (the objects stick together).

© Copyright 2012 Pearson Education, Inc. All rights reserved. This material is protected under all copyright laws as they currently exist. No portion of this material may be reproduced, in any form or by any means, without permission in writing from the publisher.

8.46.

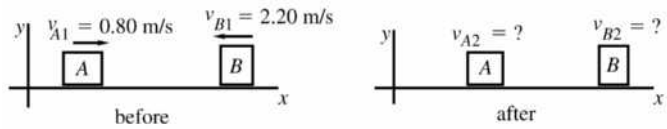

Figure 8.46

IDENTIFY: No net external horizontal force so P_x is conserved. Elastic collision so $K_1 = K_2$ and can use Eq. 8.27.

SET UP:

EXECUTE: From conservation of x-component of momentum:

$$m_A v_{A1x} + m_B v_{B1x} = m_A v_{A2x} + m_B v_{B2x}$$

$$m_A v_{A1} - m_B v_{B1} = m_A v_{A2x} + m_B v_{B2x}$$

$$(0.150\text{ kg})(0.80\text{ m/s}) - (0.300\text{ kg})(2.20\text{ m/s}) = (0.150\text{ kg})v_{A2x} + (0.300\text{ kg})v_{B2x}$$

$$-3.60\text{ m/s} = v_{\text{A}2x} + 2v_{B2x}$$

From the relative velocity equation for an elastic collision Eq. 8.27:

$$v_{B2x} - v_{A2x} = -(v_{B1x} - v_{A1x}) = -(-2.20\text{ m/s} - 0.80\text{ m/s}) = +3.00\text{ m/s}$$

$$3.00\text{ m/s} = -v_{\text{A}2x} + v_{B2x}$$

Adding the two equations gives $-0.60\text{ m/s} = 3v_{B2x}$ and $v_{B2x} = -0.20$ m/s. Then $v_{A2x} = v_{B2x} - 3.00\text{ m/s} = -3.20$ m/s.

The 0.150 kg glider (A) is moving to the left at 3.20 m/s and the 0.300 kg glider (B) is moving to the left at 0.20 m/s.

EVALUATE: We can use our v_{A2x} and v_{B2x} to show that P_x is constant and $K_1 = K_2$

8.47. **IDENTIFY:** When the spring is compressed the maximum amount the two blocks aren't moving relative to each other and have the same velocity $\vec{V}$ relative to the surface. Apply conservation of momentum to find V and conservation of energy to find the energy stored in the spring. Since the collision is elastic, Eqs. 8.24 and 8.25 give the final velocity of each block after the collision.

SET UP: Let $+x$ be the direction of the initial motion of A.

EXECUTE: **(a)** Momentum conservation gives $(2.00\text{ kg})(2.00\text{ m/s}) = (12.0\text{ kg})V$ and $V = 0.333$ m/s. Both blocks are moving at 0.333 m/s, in the direction of the initial motion of block A. Conservation of energy says the initial kinetic energy of A equals the total kinetic energy at maximum compression plus the potential energy U_b stored in the bumpers: $\frac{1}{2}(2.00\text{ kg})(2.00\text{ m/s})^2 = U_\text{b} + \frac{1}{2}(12.0\text{ kg})(0.333\text{ m/s})^2$ and $U_\text{b} = 3.33$ J.

(b) $v_{A2x} = \left(\dfrac{m_A - m_B}{m_A + m_B}\right)v_{A1x} = \left(\dfrac{2.00\text{ kg} - 10.0\text{ kg}}{12.0\text{ kg}}\right)(2.00\text{ m/s}) = -1.33$ m/s. Block A is moving in the $-x$ direction at 1.33 m/s.

$v_{B2x} = \left(\dfrac{2m_A}{m_A + m_B}\right)v_{A1x} = \dfrac{2(2.00\text{ kg})}{12.0\text{ kg}}(2.00\text{ m/s}) = +0.667$ m/s. Block B is moving in the $+x$ direction at 0.667 m/s.

EVALUATE: When the spring is compressed the maximum amount the system must still be moving in order to conserve momentum.

8.48. **IDENTIFY:** Since the collision is elastic, both momentum conservation and Eq. 8.27 apply.

SET UP: Let object A be the 30.0 g marble and let object B be the 10.0 g marble. Let $+x$ be to the right.

EXECUTE: **(a)** Conservation of momentum gives

$(0.0300\text{ kg})(0.200\text{ m/s}) + (0.0100\text{ kg})(-0.400\text{ m/s}) = (0.0300\text{ kg})v_{A2x} + (0.0100\text{ kg})v_{B2x}$.

© Copyright 2012 Pearson Education, Inc. All rights reserved. This material is protected under all copyright laws as they currently exist. No portion of this material may be reproduced, in any form or by any means, without permission in writing from the publisher.

$3v_{A2x} + v_{B2x} = 0.200$ m/s. Eq. 8.27 says $v_{B2x} - v_{A2x} = -(-0.400 \text{ m/s} - 0.200 \text{ m/s}) = +0.600$ m/s. Solving this pair of equations gives $v_{A2x} = -0.100$ m/s and $v_{B2x} = +0.500$ m/s. The 30.0 g marble is moving to the left at 0.100 m/s and the 10.0 g marble is moving to the right at 0.500 m/s.

(b) For marble A, $\Delta P_{Ax} = m_A v_{A2x} - m_A v_{A1x} = (0.0300 \text{ kg})(-0.100 \text{ m/s} - 0.200 \text{ m/s}) = -0.00900 \text{ kg}\cdot\text{m/s}$.

For marble B, $\Delta P_{Bx} = m_B v_{B2x} - m_B v_{B1x} = (0.0100 \text{ kg})(0.500 \text{ m/s} - [-0.400 \text{ m/s}]) = +0.00900 \text{ kg}\cdot\text{m/s}$.

The changes in momentum have the same magnitude and opposite sign.

(c) For marble A, $\Delta K_A = \frac{1}{2}m_A v_{A2}^2 - \frac{1}{2}m_A v_{A1}^2 = \frac{1}{2}(0.0300 \text{ kg})([0.100 \text{ m/s}]^2 - [0.200 \text{ m/s}]^2) = -4.5\times10^{-4}$ J.

For marble B, $\Delta K_B = \frac{1}{2}m_B v_{B2}^2 - \frac{1}{2}m_B v_{B1}^2 = \frac{1}{2}(0.0100 \text{ kg})([0.500 \text{ m/s}]^2 - [0.400 \text{ m/s}]^2) = +4.5\times10^{-4}$ J.

The changes in kinetic energy have the same magnitude and opposite sign.

EVALUATE: The results of parts **(b)** and **(c)** show that momentum and kinetic energy are conserved in the collision.

8.49. **IDENTIFY:** Eqs. 8.24 and 8.25 apply, with object A being the neutron.

SET UP: Let $+x$ be the direction of the initial momentum of the neutron. The mass of a neutron is $m_\text{n} = 1.0$ u.

EXECUTE: **(a)** $v_{A2x} = \left(\dfrac{m_A - m_B}{m_A + m_B}\right)v_{A1x} = \dfrac{1.0 \text{ u} - 2.0 \text{ u}}{1.0 \text{ u} + 2.0 \text{ u}}v_{A1x} = -v_{A1x}/3.0$. The speed of the neutron after the collision is one-third its initial speed.

(b) $K_2 = \frac{1}{2}m_\text{n}v_\text{n}^2 = \frac{1}{2}m_\text{n}(v_{A1}/3.0)^2 = \dfrac{1}{9.0}K_1$.

(c) After n collisions, $v_{A2} = \left(\dfrac{1}{3.0}\right)^n v_{A1}\cdot\left(\dfrac{1}{3.0}\right)^n = \dfrac{1}{59{,}000}$, so $3.0^n = 59{,}000$. $n\log 3.0 = \log 59{,}000$ and $n = 10$.

EVALUATE: Since the collision is elastic, in each collision the kinetic energy lost by the neutron equals the kinetic energy gained by the deuteron.

8.50. **IDENTIFY:** Elastic collision. Solve for mass and speed of target nucleus.

SET UP: **(a)** Let A be the proton and B be the target nucleus. The collision is elastic, all velocities lie along a line, and B is at rest before the collision. Hence the results of Eqs. 8.24 and 8.25 apply.

EXECUTE: Eq. 8.24: $m_B(v_x + v_{Ax}) = m_A(v_x - v_{Ax})$, where v_x is the velocity component of A before the collision and v_{Ax} is the velocity component of A after the collision. Here, $v_x = 1.50\times10^7$ m/s (take direction of incident beam to be positive) and $v_{Ax} = -1.20\times10^7$ m/s (negative since traveling in direction opposite to incident beam).

$$m_B = m_A\left(\frac{v_x - v_{Ax}}{v_x + v_{Ax}}\right) = m\left(\frac{1.50\times10^7 \text{ m/s} + 1.20\times10^7 \text{ m/s}}{1.50\times10^7 \text{ m/s} - 1.20\times10^7 \text{ m/s}}\right) = m\left(\frac{2.70}{0.30}\right) = 9.00m.$$

(b) Eq. 8.25: $v_{Bx} = \left(\dfrac{2m_A}{m_A + m_B}\right)v = \left(\dfrac{2m}{m + 9.00m}\right)(1.50\times10^7 \text{ m/s}) = 3.00\times10^6$ m/s.

EVALUATE: Can use our calculated v_{Bx} and m_B to show that P_x is constant and that $K_1 = K_2$.

8.51. **IDENTIFY:** Apply Eq. 8.28.

SET UP: $m_A = 0.300$ kg, $m_B = 0.400$ kg, $m_C = 0.200$ kg.

EXECUTE: $x_\text{cm} = \dfrac{m_A x_A + m_B x_B + m_C x_C}{m_A + m_B + m_C}$.

$$x_\text{cm} = \frac{(0.300 \text{ kg})(0.200 \text{ m}) + (0.400 \text{ kg})(0.100 \text{ m}) + (0.200 \text{ kg})(-0.300 \text{ m})}{0.300 \text{ kg} + 0.400 \text{ kg} + 0.200 \text{ kg}} = 0.0444 \text{ m}.$$

$$y_\text{cm} = \frac{m_A y_A + m_B y_B + m_C y_C}{m_A + m_B + m_C}.$$

© Copyright 2012 Pearson Education, Inc. All rights reserved. This material is protected under all copyright laws as they currently exist. No portion of this material may be reproduced, in any form or by any means, without permission in writing from the publisher.

$$y_{cm} = \frac{(0.300\text{ kg})(0.300\text{ m}) + (0.400\text{ kg})(-0.400\text{ m}) + (0.200\text{ kg})(0.600\text{ m})}{0.300\text{ kg} + 0.400\text{ kg} + 0.200\text{ kg}} = 0.0556\text{ m}.$$

EVALUATE: There is mass at both positive and negative x and at positive and negative y and therefore the center of mass is close to the origin.

8.52.

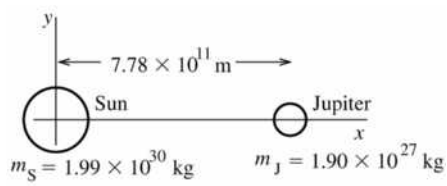

Figure 8.52

IDENTIFY: Calculate x_{cm}.

SET UP: Apply Eq. 8.28 with the sun as mass 1 and Jupiter as mass 2. Take the origin at the sun and let Jupiter lie on the positive x-axis.

$$x_{cm} = \frac{m_1x_1 + m_2x_2}{m_1 + m_2}$$

EXECUTE: $x_1 = 0$ and $x_2 = 7.78\times10^{11}$ m

$$x_{cm} = \frac{(1.90\times10^{27}\text{ kg})(7.78\times10^{11}\text{ m})}{1.99\times10^{30}\text{ kg} + 1.90\times10^{27}\text{ kg}} = 7.42\times10^{8}\text{ m}$$

The center of mass is 7.42×10^{8} m from the center of the sun and is on the line connecting the centers of the sun and Jupiter. The sun's radius is 6.96×10^{8} m so the center of mass lies just outside the sun.

EVALUATE: The mass of the sun is much greater than the mass of Jupiter so the center of mass is much closer to the sun. For each object we have considered all the mass as being at the center of mass (geometrical center) of the object.

8.53. **IDENTIFY:** The location of the center of mass is given by Eq. 8.48. The mass can be expressed in terms of the diameter. Each object can be replaced by a point mass at its center.

SET UP: Use coordinates with the origin at the center of Pluto and the $+x$ direction toward Charon, so $x_P = 0$, $x_C = 19{,}700$ km. $m = \rho V = \rho\frac{4}{3}\pi r^3 = \frac{1}{6}\rho\pi d^3$.

EXECUTE: $x_{cm} = \frac{m_Px_P + m_Cx_C}{m_P + m_C} = \left(\frac{m_C}{m_P + m_C}\right)x_C = \left(\frac{\frac{1}{6}\rho\pi d_C^3}{\frac{1}{6}\rho\pi d_P^3 + \frac{1}{6}\rho\pi d_C^3}\right)x_C = \left(\frac{d_C^3}{d_P^3 + d_C^3}\right)x_C.$

$$x_{cm} = \left(\frac{[1250\text{ km}]^3}{[2370\text{ km}]^3 + [1250\text{ km}]^3}\right)(19{,}700\text{ km}) = 2.52\times10^{3}\text{ km}.$$

The center of mass of the system is 2.52×10^{3} km from the center of Pluto.

EVALUATE: The center of mass is closer to Pluto because Pluto has more mass than Charon.

8.54. **IDENTIFY:** Apply Eqs. 8.28, 8.30 and 8.32. There is only one component of position and velocity.

SET UP: $m_A = 1200$ kg, $m_B = 1800$ kg. $M = m_A + m_B = 3000$ kg. Let $+x$ be to the right and let the origin be at the center of mass of the station wagon.

EXECUTE: **(a)** $x_{cm} = \frac{m_Ax_A + m_Bx_B}{m_A + m_B} = \frac{0 + (1800\text{ kg})(40.0\text{ m})}{1200\text{ kg} + 1800\text{ kg}} = 24.0\text{ m}.$

The center of mass is between the two cars, 24.0 m to the right of the station wagon and 16.0 m behind the lead car.

(b) $P_x = m_Av_{A,x} + m_Bv_{B,x} = (1200\text{ kg})(12.0\text{ m/s}) + (1800\text{ kg})(20.0\text{ m/s}) = 5.04\times10^{4}\text{ kg}\cdot\text{m/s}.$

(c) $v_{cm,x} = \frac{m_Av_{A,x} + m_Bv_{B,x}}{m_A + m_B} = \frac{(1200\text{ kg})(12.0\text{ m/s}) + (1800\text{ kg})(20.0\text{ m/s})}{1200\text{ kg} + 1800\text{ kg}} = 16.8\text{ m/s}.$

© Copyright 2012 Pearson Education, Inc. All rights reserved. This material is protected under all copyright laws as they currently exist. No portion of this material may be reproduced, in any form or by any means, without permission in writing from the publisher.

(d) $P_x = Mv_{\text{cm}-x} = (3000\text{ kg})(16.8\text{ m/s}) = 5.04\times10^4\text{ kg}\cdot\text{m/s}$, the same as in part (b).

EVALUATE: The total momentum can be calculated either as the vector sum of the momenta of the individual objects in the system, or as the total mass of the system times the velocity of the center of mass.

8.55. **IDENTIFY:** Use Eq. 8.28 to find the x and y coordinates of the center of mass of the machine part for each configuration of the part. In calculating the center of mass of the machine part, each uniform bar can be represented by a point mass at its geometrical center.

SET UP: Use coordinates with the axis at the hinge and the $+x$ and $+y$ axes along the horizontal and vertical bars in the figure in the problem. Let (x_i, y_i) and (x_f, y_f) be the coordinates of the bar before and after the vertical bar is pivoted. Let object 1 be the horizontal bar, object 2 be the vertical bar and 3 be the ball.

EXECUTE: $x_\text{i} = \dfrac{m_1x_1 + m_2x_2 + m_3x_3}{m_1 + m_2 + m_3} = \dfrac{(4.00\text{ kg})(0.750\text{ m}) + 0 + 0}{4.00\text{ kg} + 3.00\text{ kg} + 2.00\text{ kg}} = 0.333\text{ m}.$

$$y_\text{i} = \frac{m_1y_1 + m_2y_2 + m_3y_3}{m_1 + m_2 + m_3} = \frac{0 + (3.00\text{ kg})(0.900\text{ m}) + (2.00\text{ kg})(1.80\text{ m})}{9.00\text{ kg}} = 0.700\text{ m}.$$

$$x_\text{f} = \frac{(4.00\text{ kg})(0.750\text{ m}) + (3.00\text{ kg})(-0.900\text{ m}) + (2.00\text{ kg})(-1.80\text{ m})}{9.00\text{ kg}} = -0.366\text{ m}.$$

$y_\text{f} = 0$. $x_\text{f} - x_\text{i} = -0.700\text{ m}$ and $y_\text{f} - y_\text{i} = -0.700\text{ m}$. The center of mass moves 0.700 m to the right and 0.700 m upward.

EVALUATE: The vertical bar moves upward and to the right so it is sensible for the center of mass of the machine part to move in these directions.

8.56. **IDENTIFY:** Use Eq. 8.28.

SET UP: The target variable is m_1.

EXECUTE: $x_\text{cm} = 2.0\text{ m}$, $y_\text{cm} = 0$

$$x_\text{cm} = \frac{m_1x_1 + m_2x_2}{m_1 + m_2} = \frac{m_1(0) + (0.10\text{ kg})(8.0\text{ m})}{m_1 + (0.10\text{ kg})} = \frac{0.80\text{ kg}\cdot\text{m}}{m_1 + 0.10\text{ kg}}.$$

$$x_\text{cm} = 2.0\text{ m gives } 2.0\text{ m} = \frac{0.80\text{ kg}\cdot\text{m}}{m_1 + 0.10\text{ kg}}.$$

$$m_1 + 0.10\text{ kg} = \frac{0.80\text{ kg}\cdot\text{m}}{2.0\text{ m}} = 0.40\text{ kg}.$$

$$m_1 = 0.30\text{ kg}.$$

EVALUATE: The cm is closer to m_1 so its mass is larger then m_2.

(b) IDENTIFY: Use Eq. 8.32 to calculate $\vec{P}$.

SET UP: $\vec{v}_\text{cm}$ (5.0 m/s) $\hat{\boldsymbol{i}}$.

$$\vec{P} = M\vec{v}_\text{cm} = (0.10\text{ kg} + 0.30\text{ kg})(5.0\text{ m/s})\,\hat{\boldsymbol{i}} = (2.0\text{ kg}\cdot\text{m/s})\hat{\boldsymbol{i}}.$$

(c) IDENTIFY: Use Eq. 8.31.

SET UP: $\vec{v}_\text{cm} = \dfrac{m_1\vec{v}_1 + m_2\vec{v}_2}{m_1 + m_2}$. The target variable is $\vec{v}_1$. Particle 2 at rest says $v_2 = 0$.

EXECUTE: $\vec{v}_1 = \left(\dfrac{m_1 + m_2}{m_1}\right)\vec{v}_\text{cm} = \left(\dfrac{0.30\text{ kg} + 0.10\text{ kg}}{0.30\text{ kg}}\right)(5.00\text{ m/s})\hat{\boldsymbol{i}} = (6.7\text{ m/s})\hat{\boldsymbol{i}}.$

EVALUATE: Using the result of part (c) we can calculate $\vec{p}_1$ and $\vec{p}_2$ and show that $\vec{P}$ as calculated in part (b) does equal $\vec{p}_1 + \vec{p}_2$.

8.57. **IDENTIFY:** There is no net external force on the system of James, Ramon and the rope and the momentum of the system is conserved and the velocity of its center of mass is constant. Initially there is no motion, and the velocity of the center of mass remains zero after Ramon has started to move.

© Copyright 2012 Pearson Education, Inc. All rights reserved. This material is protected under all copyright laws as they currently exist. No portion of this material may be reproduced, in any form or by any means, without permission in writing from the publisher.

SET UP: Let $+x$ be in the direction of Ramon's motion. Ramon has mass $m_R = 60.0$ kg and James has mass $m_J = 90.0$ kg.

EXECUTE: $v_{cm\text{-}x} = \dfrac{m_R v_{Rx} + m_J v_{Jx}}{m_R + m_J} = 0.$

$$v_{Jx} = -\left(\frac{m_R}{m_J}\right)v_{Rx} = -\left(\frac{60.0\text{ kg}}{90.0\text{ kg}}\right)(0.700\text{ m/s}) = -0.47\text{ m/s}.$$ James' speed is 0.47 m/s.

EVALUATE: As they move, the two men have momenta that are equal in magnitude and opposite in direction, and the total momentum of the system is zero. Also, Example 8.14 shows that Ramon moves farther than James in the same time interval. This is consistent with Ramon having a greater speed.

8.58. **(a) IDENTIFY** and **SET UP:** Apply Eq. 8.28 and solve for m_1 and m_2.

EXECUTE: $y_{cm} = \dfrac{m_1 y_1 + m_2 y_2}{m_1 + m_2}$

$$m_1 + m_2 = \frac{m_1 y_1 + m_2 y_2}{y_{cm}} = \frac{m_1(0) + (0.50\text{ kg})(6.0\text{ m})}{2.4\text{ m}} = 1.25\text{ kg}$$ and $m_1 = 0.75$ kg.

EVALUATE: y_{cm} is closer to m_1 since $m_1 > m_2$.

(b) IDENTIFY and **SET UP:** Apply $\vec{a} = d\vec{v}/dt$ for the cm motion.

EXECUTE: $\vec{a}_{cm} = \dfrac{d\vec{v}_{cm}}{dt} = (1.5\text{ m/s}^3)t\hat{i}.$

(c) IDENTIFY and **SET UP:** Apply Eq. 8.34.

EXECUTE: $\sum \vec{F}_{ext} = M\vec{a}_{cm} = (1.25\text{ kg})(1.5\text{ m/s}^3)t\hat{i}.$

At $t = 3.0$ s, $\sum \vec{F}_{ext} = (1.25\text{ kg})(1.5\text{ m/s}^3)(3.0\text{ s})\hat{i} = (5.6\text{ N})\hat{i}.$

EVALUATE: $v_{cm\text{-}x}$ is positive and increasing so $a_{cm\text{-}x}$ is positive and $\vec{F}_{ext}$ is in the $+x$-direction. There is no motion and no force component in the y-direction.

8.59. **IDENTIFY:** Apply $\sum \vec{F} = \dfrac{d\vec{P}}{dt}$ to the airplane.

SET UP: $\dfrac{d}{dt}(t^n) = nt^{n-1}$. $1\text{ N} = 1\text{ kg}\cdot\text{m/s}^2$

EXECUTE: $\dfrac{d\vec{P}}{dt} = [-(1.50\text{ kg}\cdot\text{m/s}^3)t]\,\vec{i} + (0.25\text{ kg}\cdot\text{m/s}^2)\,\vec{j}$. $F_x = -(1.50\text{ N/s})t$, $F_y = 0.25$ N, $F_z = 0$.

EVALUATE: There is no momentum or change in momentum in the z direction and there is no force component in this direction.

8.60.

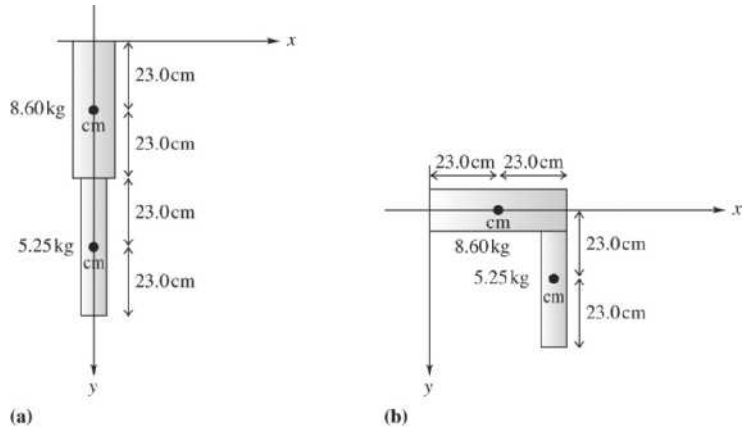

Figure 8.60

IDENTIFY: Raising your leg changes the location of its center of mass and hence the location of your body's center of mass.

SET UP: The leg in each position is sketched in Figures 8.60a and 8.60b. Use the coordinates shown. The mass of each part of the leg may be taken as concentrated at the center of that part. The location of the x coordinate of the center of mass of two particles is $x_{cm} = \dfrac{m_1 x_1 + m_2 x_2}{m_1 + m_2}$. and likewise for the y coordinate.

© Copyright 2012 Pearson Education, Inc. All rights reserved. This material is protected under all copyright laws as they currently exist. No portion of this material may be reproduced, in any form or by any means, without permission in writing from the publisher.

EXECUTE: **(a)** $x_{cm} = 0,\ y_{cm} = \dfrac{(23.0\text{ cm})(8.60\text{ kg}) + (69.0\text{ cm})(5.25\text{ kg})}{8.60\text{ kg} + 5.25\text{ kg}} = 40.4\text{ cm}.$ The center of mass of the leg is 40.4 cm below the hip.

(b) $x_{cm} = \dfrac{(23.0\text{ cm})(8.60\text{ kg}) + (46.0\text{ cm})(5.25\text{ kg})}{8.60\text{ kg} + 5.25\text{ kg}} = 31.7\text{ cm}$ and $y_{cm} = \dfrac{0 + (23.0\text{ cm})(5.25\text{ kg})}{8.60\text{ kg} + 5.25\text{ kg}} = 8.7\text{ cm}.$

The center of mass is a vertical distance of 8.7 cm below the hip and a horizontal distance of 31.7 cm from the hip.

EVALUATE: Since the body is not a rigid object, the location of its center of mass is not fixed.

8.61. **IDENTIFY:** $a = -\dfrac{v_{ex}}{m}\dfrac{dm}{dt}.$ Assume that dm/dt is constant over the 5.0 s interval, since m doesn't change much during that interval. The thrust is $F = -v_{ex}\dfrac{dm}{dt}.$

SET UP: Take m to have the constant value $110\text{ kg} + 70\text{ kg} = 180\text{ kg}.$ dm/dt is negative since the mass of the MMU decreases as gas is ejected.

EXECUTE: **(a)** $\dfrac{dm}{dt} = -\dfrac{m}{v_{ex}}a = -\left(\dfrac{180\text{ kg}}{490\text{ m/s}}\right)(0.029\text{ m/s}^2) = -0.0106\text{ kg/s}.$ In 5.0 s the mass that is ejected is $(0.0106\text{ kg/s})(5.0\text{ s}) = 0.053\text{ kg}.$

(b) $F = -v_{ex}\dfrac{dm}{dt} = -(490\text{ m/s})(-0.0106\text{ kg/s}) = 5.19\text{ N}.$

EVALUATE: The mass change in the 5.0 s is a very small fraction of the total mass m, so it is accurate to take m to be constant.

8.62. **IDENTIFY:** Use Eq. 8.38, applied to a finite time interval.

SET UP: $v_{ex} = 1600\text{ m/s}$

EXECUTE: **(a)** $F = -v_{ex}\dfrac{\Delta m}{\Delta t} = -(1600\text{ m/s})\dfrac{-0.0500\text{ kg}}{1.00\text{ s}} = +80.0\text{ N}.$

(b) The absence of atmosphere would not prevent the rocket from operating. The rocket could be steered by ejecting the gas in a direction with a component perpendicular to the rocket's velocity and braked by ejecting it in a direction parallel (as opposed to antiparallel) to the rocket's velocity.

EVALUATE: The thrust depends on the speed of the ejected gas relative to the rocket and on the mass of gas ejected per second.

8.63. **IDENTIFY** and **SET UP:** $(F_{av})\Delta t = J$ relates the impulse J to the average thrust $F_{av}.$ Eq. 8.38 applied to a finite time interval gives $F_{av} = -v_{ex}\dfrac{\Delta m}{\Delta t}.$ $v - v_0 = v_{ex}\ln\left(\dfrac{m_0}{m}\right).$ The remaining mass m after 1.70 s is 0.0133 kg.

© Copyright 2012 Pearson Education, Inc. All rights reserved. This material is protected under all copyright laws as they currently exist. No portion of this material may be reproduced, in any form or by any means, without permission in writing from the publisher.

EXECUTE: **(a)** $F_{av} = \dfrac{J}{\Delta t} = \dfrac{10.0\ \text{N}\cdot\text{s}}{1.70\ \text{s}} = 5.88\ \text{N}.$ $F_{av}/F_{max} = 0.442.$

(b) $v_{ex} = -\dfrac{F_{av}\Delta t}{-0.0125\ \text{kg}} = 800\ \text{m/s}.$

(c) $v_0 = 0$ and $v = v_{ex}\ln\left(\dfrac{m_0}{m}\right) = (800\ \text{m/s})\ln\left(\dfrac{0.0258\ \text{kg}}{0.0133\ \text{kg}}\right) = 530\ \text{m/s}.$

EVALUATE: The acceleration of the rocket is not constant. It increases as the mass remaining decreases.

8.64. **IDENTIFY** and **SET UP:** Use Eq. 8.40: $v - v_0 = v_{ex}\ln(m_0/m)$.

$v_0 = 0$ ("fired from rest"), so $v/v_{ex} = \ln(m_0/m)$.

Thus $m_0/m = e^{v/v_{ex}}$, or $m/m_0 = e^{-v/v_{ex}}$.

If v is the final speed then m is the mass left when all the fuel has been expended; m/m_0 is the fraction of the initial mass that is not fuel.

(a) EXECUTE: $v = 1.00\times10^{-3}c = 3.00\times10^{5}$ m/s gives

$$m/m_0 = e^{-(3.00\times10^5\ \text{m/s})/(2000\ \text{m/s})} = 7.2\times10^{-66}.$$

EVALUATE: This is clearly not feasible, for so little of the initial mass to not be fuel.

(b) EXECUTE: $v = 3000$ m/s gives $m/m_0 = e^{-(3000\ \text{m/s})/(2000\ \text{m/s})} = 0.223.$

EVALUATE: 22.3% of the total initial mass not fuel, so 77.7% is fuel; this is possible.

8.65. **IDENTIFY:** $v - v_0 = v_{ex}\ln\left(\dfrac{m_0}{m}\right).$

SET UP: $v_0 = 0.$

EXECUTE: $\ln\left(\dfrac{m_0}{m}\right) = \dfrac{v}{v_{ex}} = \dfrac{8.00\times10^3\ \text{m/s}}{2100\ \text{m/s}} = 3.81$ and $\dfrac{m_0}{m} = e^{3.81} = 45.2.$

EVALUATE: Note that the final speed of the rocket is greater than the relative speed of the exhaust gas.

8.66. **IDENTIFY:** The westward force changes the westward momentum of the girl and gives her an acceleration in the westward direction. Since it changes her speed, it does work on her.

SET UP: We use $\int_{t_1}^{t_2}\vec{F}(t)dt = \vec{p}_2 - \vec{p}_1$ to find the time for her final momentum to reach $60.0\ \text{kg}\cdot\text{m/s}$ in the westward direction, the work-energy theorem, $W_{tot} = K_2 - K_1$, to find the work done on her, and $F_x = ma_x$ to find her acceleration.

EXECUTE: **(a)** Let $+x$ be toward the east. $p_{1x} = +90.0\ \text{kg}\cdot\text{m/s}$ and $F_x(t) = -(8.20\ \text{N/s})t$. We want t_2 and have $t_1 = 0$. So $p_{2x} = p_{1x} + \int_{t_1}^{t_2}F_x(t)dt = +90.0\ \text{kg}\cdot\text{m/s} - (8.20\ \text{N/s})\int_0^{t_2}tdt = 90.0\ \text{kg}\cdot\text{m/s} - (4.10\ \text{N/s})t_2^2$. We know that $p_{2x} = -60.0\ \text{kg}\cdot\text{m/s}$, so $-60.0\ \text{kg}\cdot\text{m/s} = 90.0\ \text{kg}\cdot\text{m/s} - (4.10\ \text{N/s})t_2^2$, which gives $t_2 = 6.05$ s.

(b) $W_{tot} = K_2 - K_1$ and $K = \dfrac{p^2}{2m}$. $K_1 = \dfrac{p_{1x}^2}{2m} = \dfrac{(90.0\ \text{kg}\cdot\text{m/s})^2}{2(40.0\ \text{kg})} = 101.2\ \text{J}$ and

$K_2 = \dfrac{p_{2x}^2}{2m} = \dfrac{(60.0\ \text{kg}\cdot\text{m/s})^2}{2(40.0\ \text{kg})} = 45.0\ \text{J}.$ $W_{tot} = K_2 - K_1 = 45.0\ \text{J} - 101.2\ \text{J} = -56.2\ \text{J}.$

(c) At $t = 6.05$ s, $F = (8.20\ \text{N/s})(6.05\ \text{s}) = 49.61\ \text{N}$, so $a = \dfrac{F}{m} = 1.24\ \text{m/s}^2.$

EVALUATE: The girl is initially moving eastward and the force on her is westward, so it reverses her momentum and does negative work on her which decreases her kinetic energy.

8.67. **IDENTIFY:** Use the heights to find v_{1y} and v_{2y}, the velocity of the ball just before and just after it strikes the slab. Then apply $J_y = F_y\Delta t = \Delta p_y$.

SET UP: Let $+y$ be downward.

© Copyright 2012 Pearson Education, Inc. All rights reserved. This material is protected under all copyright laws as they currently exist. No portion of this material may be reproduced, in any form or by any means, without permission in writing from the publisher.

EXECUTE: **(a)** $\frac{1}{2}mv^2 = mgh$ so $v = \pm\sqrt{2gh}$.

$v_{1y} = +\sqrt{2(9.80\text{ m/s}^2)(2.00\text{ m})} = 6.26\text{ m/s}$. $v_{2y} = -\sqrt{2(9.80\text{ m/s}^2)(1.60\text{ m})} = -5.60\text{ m/s}$.

$$J_y = \Delta p_y = m(v_{2y} - v_{1y}) = (40.0\times10^{-3}\text{ kg})(-5.60\text{ m/s} - 6.26\text{ m/s}) = -0.474\text{ kg}\cdot\text{m/s}.$$

The impulse is $0.474\text{ kg}\cdot\text{m/s}$, upward.

(b) $F_y = \dfrac{J_y}{\Delta t} = \dfrac{-0.474\text{ kg}\cdot\text{m/s}}{2.00\times10^{-3}\text{ s}} = -237\text{ N}$. The average force on the ball is 237 N, upward.

EVALUATE: The upward force on the ball changes the direction of its momentum.

8.68. **IDENTIFY:** Momentum is conserved in the explosion. At the highest point the velocity of the boulder is zero. Since one fragment moves horizontally the other fragment also moves horizontally. Use projectile motion to relate the initial horizontal velocity of each fragment to its horizontal displacement.

SET UP: Use coordinates where $+x$ is north. Since both fragments start at the same height with zero vertical component of velocity, the time in the air, t, is the same for both. Call the fragments A and B, with A being the one that lands to the north. Therefore, $m_B = 3m_A$.

EXECUTE: Apply $P_{1x} = P_{2x}$ to the collision: $0 = m_A v_{Ax} + m_B v_{Bx}$. $v_{Bx} = -\dfrac{m_A}{m_B}v_{Ax} = -v_{Ax}/3$. Apply projectile motion to the motion after the collision: $x - x_0 = v_{0x}t$. Since t is the same, $\dfrac{(x-x_0)_A}{v_{Ax}} = \dfrac{(x-x_0)_B}{v_{Bx}}$ and $(x-x_0)_B = \left(\dfrac{v_{Bx}}{v_{Ax}}\right)(x-x_0)_A = \left(\dfrac{-v_{Ax}/3}{v_{Ax}}\right)(x-x_0)_A = -(318\text{ m})/3 = -106\text{ m}$. The other fragment lands 106 m directly south of the point of explosion.

EVALUATE: The fragment that has three times the mass travels one-third as far.

8.69. **IDENTIFY:** The impulse, force and change in velocity are related by Eq. 8.9.

SET UP: $m = w/g = 0.0571\text{ kg}$. Since the force is constant, $\vec{F} = \vec{F}_{\text{av}}$.

EXECUTE: **(a)** $J_x = F_x\Delta t = (-380\text{ N})(3.00\times10^{-3}\text{ s}) = -1.14\text{ N}\cdot\text{s}$.

$J_y = F_y\Delta t = (110\text{ N})(3.00\times10^{-3}\text{ s}) = 0.330\text{ N}\cdot\text{s}$.

(b) $v_{2x} = \dfrac{J_x}{m} + v_{1x} = \dfrac{-1.14\text{ N}\cdot\text{s}}{0.0571\text{ kg}} + 20.0\text{ m/s} = 0.04\text{ m/s}$.

$v_{2y} = \dfrac{J_y}{m} + v_{1y} = \dfrac{0.330\text{ N}\cdot\text{s}}{0.0571\text{ kg}} + (-4.0\text{ m/s}) = +1.8\text{ m/s}$.

EVALUATE: The change in velocity $\Delta\vec{v}$ is in the same direction as the force, so $\Delta\vec{v}$ has a negative x component and a positive y component.

8.70. **IDENTIFY:** The total momentum of the system is conserved and is equal to zero, since the pucks are released from rest.

SET UP: Each puck has the same mass m. Let $+x$ be east and $+y$ be north. Let object A be the puck that moves west. All three pucks have the same speed v.

EXECUTE: $P_{1x} = P_{2x}$ gives $0 = -mv + mv_{Bx} + mv_{Cx}$ and $v = v_{Bx} + v_{Cx}$. $P_{1y} = P_{2y}$ gives $0 = mv_{By} + mv_{Cy}$ and $v_{By} = -v_{Cy}$. Since $v_B = v_C$ and the y components are equal in magnitude, the x components must also be equal: $v_{Bx} = v_{Cx}$ and $v = v_{Bx} + v_{Cx}$ says $v_{Bx} = v_{Cx} = v/2$. If v_{By} is positive then v_{Cy} is negative. The angle θ that puck B makes with the x axis is given by $\cos\theta = \dfrac{v/2}{v}$ and $\theta = 60°$. One puck moves in a direction $60°$ north of east and the other puck moves in a direction $60°$ south of east.

EVALUATE: Each component of momentum is separately conserved.

8.71. **IDENTIFY:** $P_x = p_{Ax} + p_{Bx}$ and $P_y = p_{Ay} + p_{By}$.

SET UP: Let object A be the convertible and object B be the SUV. Let $+x$ be west and $+y$ be south, $p_{Ax} = 0$ and $p_{By} = 0$.

© Copyright 2012 Pearson Education, Inc. All rights reserved. This material is protected under all copyright laws as they currently exist. No portion of this material may be reproduced, in any form or by any means, without permission in writing from the publisher.

EXECUTE: $P_x = (7200\text{ kg}\cdot\text{m/s})\sin 60.0° = 6235\text{ kg}\cdot\text{m/s}$, so $p_{Bx} = 6235\text{ kg}\cdot\text{m/s}$ and

$v_{Bx} = \dfrac{6235\text{ kg}\cdot\text{m/s}}{2000\text{ kg}} = 3.12\text{ m/s}$. $P_y = (7200\text{ kg}\cdot\text{m/s})\cos 60.0° = 3600\text{ kg}\cdot\text{m/s}$, so $p_{Bx} = 3600\text{ kg}\cdot\text{m/s}$

and $v_{Ay} = \dfrac{3600\text{ kg}\cdot\text{m/s}}{1500\text{ kg}} = 2.40\text{ m/s}$. The convertible has speed 2.40 m/s and the SUV has speed 3.12 m/s.

EVALUATE: Each component of the total momentum arises from a single vehicle.

8.72. **IDENTIFY:** Use a coordinate system attached to the ground. Take the x-axis to be east (along the tracks) and the y-axis to be north (parallel to the ground and perpendicular to the tracks). Then P_x is conserved and P_y is *not* conserved, due to the sideways force exerted by the tracks, the force that keeps the handcar on the tracks.

(a)

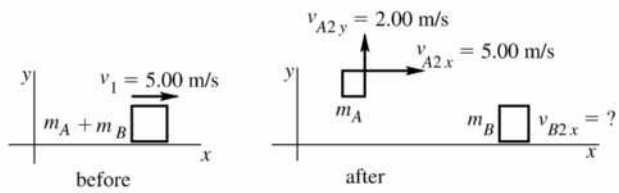

Figure 8.72a

SET UP: Let A be the 25.0 kg mass and B be the car (mass 175 kg). After the mass is thrown sideways relative to the car it still has the same eastward component of velocity, 5.00 m/s as it had before it was thrown.

P_x is conserved so $(m_A + m_B)v_1 = m_A v_{A2x} + m_B v_{B2x}$

EXECUTE: $(200\text{ kg})(5.00\text{ m/s}) = (25.0\text{ kg})(5.00\text{ m/s}) + (175\text{ kg})v_{B2x}$.

$$v_{B2x} = \frac{1000\text{ kg}\cdot\text{m/s} - 125\text{ kg}\cdot\text{m/s}}{175\text{ kg}} = 5.00\text{ m/s}.$$

The final velocity of the car is 5.00 m/s, east (unchanged).

EVALUATE: The thrower exerts a force on the mass in the y-direction and by Newton's third law the mass exerts an equal and opposite force in the $-y$-direction on the thrower and car.

(b) SET UP: We are applying $P_x = \text{constant}$ in coordinates attached to the ground, so we need the final velocity of A relative to the ground. Use the relative velocity addition equation. Then use $P_x = \text{constant}$ to find the final velocity of the car.

EXECUTE: $\vec{v}_{A/E} = \vec{v}_{A/B} + \vec{v}_{B/E}$

$v_{B/E} = +5.00$ m/s

$v_{A/B} = -5.00$ m/s (minus since the mass is moving west relative to the car). This gives $v_{A/E} = 0$; the mass is at rest relative to the earth after it is thrown backwards from the car.

As in part (a) $(m_A + m_B)v_1 = m_A v_{A2x} + m_B v_{B2x}$.

Now $v_{A2x} = 0$, so $(m_A + m_B)v_1 = m_B v_{B2x}$.

$$v_{B2x} = \left(\frac{m_A + m_B}{m_B}\right)v_1 = \left(\frac{200\text{ kg}}{175\text{ kg}}\right)(5.00\text{ m/s}) = 5.71\text{ m/s}.$$

The final velocity of the car is 5.71 m/s, east.

EVALUATE: The thrower exerts a force in the $-x$-direction so the mass exerts a force on him in the $+x$-direction and he and the car speed up.

(c)

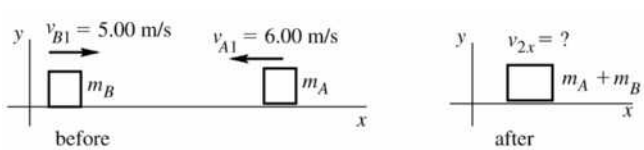

Figure 8.72b

SET UP: Let A be the 25.0 kg mass and B be the car (mass $m_B = 200$ kg).

© Copyright 2012 Pearson Education, Inc. All rights reserved. This material is protected under all copyright laws as they currently exist. No portion of this material may be reproduced, in any form or by any means, without permission in writing from the publisher.

P_x is conserved so $m_A v_{A1x} + m_B v_{B1x} = (m_A + m_B)v_{2x}$.

EXECUTE: $-m_A v_{A1} + m_B v_{B1} = (m_A + m_B)v_{2x}$.

$$v_{2x} = \frac{m_B v_{B1} - m_A v_{A1}}{m_A + m_B} = \frac{(200\text{ kg})(5.00\text{ m/s}) - (25.0\text{ kg})(6.00\text{ m/s})}{200\text{ kg} + 25.0\text{ kg}} = 3.78\text{ m/s}.$$

The final velocity of the car is 3.78 m/s, east.

EVALUATE: The mass has negative p_x so reduces the total P_x of the system and the car slows down.

8.73. **IDENTIFY:** The x and y components of the momentum of the system are conserved.

SET UP: After the collision the combined object with mass $m_{\text{tot}} = 0.100$ kg moves with velocity $\vec{v}_2$. Solve for v_{Cx} and v_{Cy}.

EXECUTE: **(a)** $P_{1x} = P_{2x}$ gives $m_A v_{Ax} + m_B v_{Bx} + m_C v_{Cx} = m_{\text{tot}} v_{2x}$.

$$v_{Cx} = -\frac{m_A v_{Ax} + m_B v_{Bx} - m_{\text{tot}} v_{2x}}{m_C}$$

$$v_{Cx} = -\frac{(0.020\text{ kg})(-1.50\text{ m/s}) + (0.030\text{ kg})(-0.50\text{ m/s})\cos 60° - (0.100\text{ kg})(0.50\text{ m/s})}{0.050\text{ kg}}.$$

$$v_{Cx} = 1.75\text{ m/s}.$$

$P_{1y} = P_{2y}$ gives $m_A v_{Ay} + m_B v_{By} + m_C v_{Cy} = m_{\text{tot}} v_{2y}$.

$$v_{Cy} = -\frac{m_A v_{Ay} + m_B v_{By} - m_{tot} v_{2y}}{m_C} = -\frac{(0.030\text{ kg})(-0.50\text{ m/s})\sin 60°}{0.050\text{ kg}} = +0.260\text{ m/s}.$$

(b) $v_C = \sqrt{v_{Cx}^2 + v_{Cy}^2} = 1.77$ m/s. $\Delta K = K_2 - K_1$.

$\Delta K = \frac{1}{2}(0.100\text{ kg})(0.50\text{ m/s})^2 - [\frac{1}{2}(0.020\text{ kg})(1.50\text{ m/s})^2 + \frac{1}{2}(0.030\text{ kg})(0.50\text{ m/s})^2 + \frac{1}{2}(0.050\text{ kg})(1.77\text{ m/s})^2]$

$\Delta K = -0.092$ J.

EVALUATE: Since there is no horizontal external force the vector momentum of the system is conserved. The forces the spheres exert on each other do negative work during the collision and this reduces the kinetic energy of the system.

8.74. **IDENTIFY:** Each component of horizontal momentum is conserved.

SET UP: Let $+x$ be east and $+y$ be north. $v_{S1y} = v_{A1x} = 0$. $v_{S2x} = (6.00\text{ m/s})\cos 37.0° = 4.79$ m/s, $v_{S2y} = (6.00\text{ m/s})\sin 37.0° = 3.61$ m/s, $v_{A2x} = (9.00\text{ m/s})\cos 23.0° = 8.28$ m/s and $v_{A2y} = -(9.00\text{ m/s})\sin 23.0° = -3.52$ m/s.

EXECUTE: $P_{1x} = P_{2x}$ gives $m_S v_{S1x} = m_S v_{S2x} + m_A v_{A2x}$.

$$v_{S1x} = \frac{m_S v_{S2x} + m_A v_{A2x}}{m_S} = \frac{(80.0\text{ kg})(4.79\text{ m/s}) + (50.0\text{ kg})(8.28\text{ m/s})}{80.0\text{ kg}} = 9.97\text{ m/s}.$$

Sam's speed before the collision was 9.97 m/s.

$P_{1y} = P_{2y}$ gives $m_A v_{A1y} = m_S v_{S2y} + m_A v_{A2y}$.

$$v_{A1y} = \frac{m_S v_{S2y} + m_A v_{A2y}}{m_S} = \frac{(80.0\text{ kg})(3.61\text{ m/s}) + (50.0\text{ kg})(-3.52\text{ m/s})}{50.0\text{ kg}} = 2.26\text{ m/s}.$$

Abigail's speed before the collision was 2.26 m/s.

(b) $\Delta K = \frac{1}{2}(80.0\text{ kg})(6.00\text{ m/s})^2 + \frac{1}{2}(50.0\text{ kg})(9.00\text{ m/s})^2 - \frac{1}{2}(80.0\text{ kg})(9.97\text{ m/s})^2 - \frac{1}{2}(50.0\text{ kg})(2.26\text{ m/s})^2$.

$\Delta K = -639$ J.

EVALUATE: The total momentum is conserved because there is no net external horizontal force. The kinetic energy decreases because the forces between the objects do negative work during the collision.

© Copyright 2012 Pearson Education, Inc. All rights reserved. This material is protected under all copyright laws as they currently exist. No portion of this material may be reproduced, in any form or by any means, without permission in writing from the publisher.

8.75. **IDENTIFY:** Apply conservation of momentum to the nucleus and its fragments. The initial momentum is zero. The ^{214}Po nucleus has mass $214(1.67\times10^{-27}\text{ kg}) = 3.57\times10^{-25}\text{ kg}$, where $1.67\times10^{-27}\text{ kg}$ is the mass of a nucleon (proton or neutron). $K = \frac{1}{2}mv^2$.

SET UP: Let $+x$ be the direction in which the alpha particle is emitted. The nucleus that is left after the decay has mass $m_\text{n} = 3.75\times10^{-25}\text{ kg} - m_\alpha = 3.57\times10^{-25}\text{ kg} - 6.65\times10^{-27}\text{ kg} = 3.50\times10^{-25}\text{ kg}$.

EXECUTE: $P_{2x} = P_{1x} = 0$ gives $m_\alpha v_\alpha + m_\text{n} v_\text{n} = 0$. $v_\text{n} = \dfrac{m_\alpha}{m_\text{n}} v_\alpha$.

$$v_\alpha = \sqrt{\frac{2K_\alpha}{m_\alpha}} = \sqrt{\frac{2(1.23\times10^{-12}\text{ J})}{6.65\times10^{-27}\text{ kg}}} = 1.92\times10^7\text{ m/s}.\quad v_\text{n} = \left(\frac{6.65\times10^{-27}\text{ kg}}{3.50\times10^{-25}\text{ kg}}\right)(1.92\times10^7\text{ m/s}) = 3.65\times10^5\text{ m/s}.$$

EVALUATE: The recoil velocity of the more massive nucleus is much less than the speed of the emitted alpha particle.

8.76. **IDENTIFY:** Kinetic energy is $K = \frac{1}{2}mv^2$ and the magnitude of the momentum is $p = mv$. The force and the time t it acts are related to the change in momentum whereas the force and distance d it acts are related to the change in kinetic energy.

SET UP: Assume the net forces are constant and let the forces and the motion be along the x axis. The impulse-momentum theorem then says $Ft = \Delta p$ and the work-energy theorem says $Fd = \Delta K$.

EXECUTE: **(a)** $K_\text{N} = \frac{1}{2}(840\text{ kg})(9.0\text{ m/s})^2 = 3.40\times10^4\text{ J}$. $K_\text{P} = \frac{1}{2}(1620\text{ kg})(5.0\text{ m/s})^2 = 2.02\times10^4\text{ J}$. The Nash has the greater kinetic energy and $\dfrac{K_\text{N}}{K_\text{P}} = 1.68$.

(b) $p_\text{N} = (840\text{ kg})(9.0\text{ m/s}) = 7.56\times10^3\text{ kg}\cdot\text{m/s}$. $p_\text{P} = (1620\text{ kg})(5.0\text{ m/s}) = 8.10\times10^3\text{ kg}\cdot\text{m/s}$. The Packard has the greater magnitude of momentum and $\dfrac{p_\text{N}}{p_\text{P}} = 0.933$.

(c) Since the cars stop, the magnitude of the change in momentum equals the initial momentum. Since $p_\text{P} > p_\text{N}$, $F_\text{P} > F_\text{N}$ and $\dfrac{F_\text{N}}{F_\text{P}} = \dfrac{p_\text{N}}{p_\text{P}} = 0.933$.

(d) Since the cars stop, the magnitude of the change in kinetic energy equals the initial kinetic energy. Since $K_\text{N} > K_\text{P}$, $F_\text{N} > F_\text{P}$ and $\dfrac{F_\text{N}}{F_\text{P}} = \dfrac{K_\text{N}}{K_\text{P}} = 1.68$.

EVALUATE: If the stopping forces were the same, the Packard would have a larger stopping time but would travel a shorter distance while stopping. This is consistent with it having a smaller initial speed.

8.77. **IDENTIFY:** Momentum is conserved during the collision, and the wood (with the clay attached) is in free fall as it falls since only gravity acts on it.

SET UP: Apply conservation of momentum to the collision to find the velocity V of the combined object just after the collision. After the collision, the wood's downward acceleration is g and it has no horizontal acceleration, so we can use the standard kinematics equations: $y - y_0 = v_{0y}t + \dfrac{1}{2}a_y t^2$ and $x - x_0 = v_{0x}t + \dfrac{1}{2}a_x t^2$.

EXECUTE: Momentum conservation gives $(0.500\text{ kg})(24.0\text{ m/s}) = (8.50\text{ kg})V$, so $V = 1.412\text{ m/s}$. Consider the projectile motion after the collision: $a_y = +9.8\text{ m/s}^2$, $v_{0y} = 0$, $y - y_0 = +2.20\text{ m}$, and t is unknown.

$y - y_0 = v_{0y}t + \dfrac{1}{2}a_y t^2$ gives $t = \sqrt{\dfrac{2(y - y_0)}{a_y}} = \sqrt{\dfrac{2(2.20\text{ m})}{9.8\text{ m/s}^2}} = 0.6701\text{ s}$. The horizontal acceleration is zero so $x - x_0 = v_{0x}t + \dfrac{1}{2}a_x t^2 = (1.412\text{ m/s})(0.6701\text{ s}) = 0.946\text{ m}$.

EVALUATE: The momentum is *not* conserved after the collision because an external force (gravity) acts on the system. Mechanical energy is *not* conserved during the collision because the clay and block stick together, making it an inelastic collision.

© Copyright 2012 Pearson Education, Inc. All rights reserved. This material is protected under all copyright laws as they currently exist. No portion of this material may be reproduced, in any form or by any means, without permission in writing from the publisher.

8.78. **IDENTIFY:** An inelastic collision (the objects stick together) occurs during which momentum is conserved, followed by a swing during which mechanical energy is conserved. The target variable is the initial speed of the bullet.

SET UP: Newton's second law, $\Sigma\vec{F} = m\vec{a}$, will relate the tension in the cord to the speed of the block during the swing. Mechanical energy is conserved after the collision, and momentum is conserved during the collision.

EXECUTE: First find the speed v of the block, at a height of 0.800 m. The mass of the combined object is 0.812 kg. $\cos\theta = \dfrac{0.8\text{ m}}{1.6\text{ m}} = 0.50$ so $\theta = 60.0^{\circ}$ is the angle the cord makes with the vertical. At this position, Newton's second law gives $T - mg\cos\theta = m\dfrac{v^2}{R}$, where we have taken force components toward the center of the circle. Solving for v gives $v = \sqrt{\dfrac{R}{m}(T - mg\cos\theta)} = \sqrt{\dfrac{1.6\text{ m}}{0.812\text{ kg}}(4.80\text{ N} - 3.979\text{ N})} = 1.272\text{ m/s}$. Now apply conservation of energy to find the velocity V of the combined object just after the collision: $\dfrac{1}{2}mV^2 = mgh + \dfrac{1}{2}mv^2$. Solving for V gives

$V = \sqrt{2gh + v^2} = \sqrt{2(9.8\text{ m/s}^2)(0.8\text{ m}) + (1.272\text{ m/s})^2} = 4.159\text{ m/s}$. Now apply conservation of momentum to the collision: $(0.012\text{ kg})v_0 = (0.812\text{ kg})(4.159\text{ m/s})$, which gives $v_0 = 281\text{ m/s}$.

EVALUATE: We cannot solve this problem in a single step because different conservation laws apply to the collision and the swing.

8.79. **IDENTIFY:** During the collision, momentum is conserved, but after the collision mechanical energy is conserved. We cannot solve this problem in a single step because the collision and the motion after the collision involve different conservation laws.

SET UP: Use coordinates where $+x$ is to the right and $+y$ is upward. Momentum is conserved during the collision, so $P_{1x} = P_{2x}$. Energy is conserved after the collision, so $K_1 = U_2$, where $K = \frac{1}{2}mv^2$ and $U = mgh$.

EXECUTE: *Collision*: There is no external horizontal force during the collision so $P_{1x} = P_{2x}$. This gives $(5.00\text{ kg})(12.0\text{ m/s}) = (10.0\text{ kg})v_2$ and $v_2 = 6.0\text{ m/s}$.

Motion after the collision: Only gravity does work and the initial kinetic energy of the combined chunks is converted entirely to gravitational potential energy when the chunk reaches its maximum height h above the valley floor. Conservation of energy gives $\frac{1}{2}m_{\text{tot}}v^2 = m_{\text{tot}}gh$ and $h = \dfrac{v^2}{2g} = \dfrac{(6.0\text{ m/s})^2}{2(9.8\text{ m/s}^2)} = 1.8\text{ m}$.

EVALUATE: After the collision the energy of the system is $\frac{1}{2}m_{\text{tot}}v^2 = \frac{1}{2}(10.0\text{ kg})(6.0\text{ m/s})^2 = 180\text{ J}$ when it is all kinetic energy and the energy is $m_{\text{tot}}gh = (10.0\text{ kg})(9.8\text{ m/s}^2)(1.8\text{ m}) = 180\text{ J}$ when it is all gravitational potential energy. Mechanical energy is conserved during the motion after the collision. But before the collision the total energy of the system is $\frac{1}{2}(5.0\text{ kg})(12.0\text{ m/s})^2 = 360\text{ J}$; 50% of the mechanical energy is dissipated during the inelastic collision of the two chunks.

8.80. **IDENTIFY:** During the inelastic collision, momentum is conserved but not mechanical energy. After the collision, momentum is not conserved and the kinetic energy of the cars is dissipated by nonconservative friction.

SET UP: Treat the collision and motion after the collision as separate events. Apply conservation of momentum to the collision and conservation of energy to the motion after the collision. The friction force on the combined cars is $\mu_{\text{k}}(m_A + m_B)g$.

EXECUTE: *Motion after the collision*: The kinetic energy of the combined cars immediately after the collision is taken away by the negative work done by friction: $\frac{1}{2}(m_A + m_B)V^2 = \mu_{\text{k}}(m_A + m_B)gd$, where $d = 7.15\text{ m}$. This gives $V = \sqrt{2\mu_{\text{k}}gd} = 9.54\text{ m/s}$.

© Copyright 2012 Pearson Education, Inc. All rights reserved. This material is protected under all copyright laws as they currently exist. No portion of this material may be reproduced, in any form or by any means, without permission in writing from the publisher.

Collision: Momentum conservation gives $m_A v_A = (m_A + m_B)V$, which gives

$$v_A = \left(\frac{m_A + m_B}{m_A}\right)V = \left(\frac{1500\text{ kg} + 1900\text{ kg}}{1500\text{ kg}}\right)(9.54\text{ m/s}) = 21.6\text{ m/s}.$$

(b) $v_A = 21.6\text{ m/s} = 48\text{ mph}$, which is 13 mph greater than the speed limit.

EVALUATE: We cannot solve this problem in a single step because the collision and the motion after the collision involve different principles (momentum conservation and energy conservation).

8.81. **IDENTIFY:** During the inelastic collision, momentum is conserved (in two dimensions), but after the collision we must use energy principles.

SET UP: The friction force is $\mu_k m_{tot} g$. Use energy considerations to find the velocity of the combined object immediately after the collision. Apply conservation of momentum to the collision. Use coordinates where $+x$ is west and $+y$ is south. For momentum conservation, we have $P_{1x} = P_{2x}$ and $P_{1y} = P_{2y}$.

EXECUTE: *Motion after collision*: The negative work done by friction takes away all the kinetic energy that the combined object has just after the collision. Calling ϕ the angle south of west at which the enmeshed cars slid, we have $\tan\phi = \dfrac{6.43\text{ m}}{5.39\text{ m}}$ and $\phi = 50.0°$. The wreckage slides 8.39 m in a direction $50.0°$ south of west. Energy conservation gives $\frac{1}{2}m_{tot}V^2 = \mu_k m_{tot} g d$, so

$V = \sqrt{2\mu_k g d} = \sqrt{2(0.75)(9.80\text{ m/s}^2)(8.39\text{ m})} = 11.1\text{ m/s}$. The velocity components are

$V_x = V\cos\phi = 7.13\text{ m/s}$; $V_y = V\sin\phi = 8.50\text{ m/s}$.

Collision: $P_{1x} = P_{2x}$ gives $(2200\text{ kg})v_{SUV} = (1500\text{ kg} + 2200\text{ kg})V_x$ and $v_{SUV} = 12\text{ m/s}$. $P_{1y} = P_{2y}$ gives $(1500\text{ kg})v_{sedan} = (1500\text{ kg} + 2200\text{ kg})V_y$ and $v_{sedan} = 21\text{ m/s}$.

EVALUATE: We cannot solve this problem in a single step because the collision and the motion after the collision involve different principles (momentum conservation and energy conservation).

8.82.

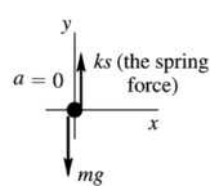

Figure 8.82a

IDENTIFY: Find *k* for the spring from the forces when the frame hangs at rest, use constant acceleration equations to find the speed of the putty just before it strikes the frame, apply conservation of momentum to the collision between the putty and the frame and then apply conservation of energy to the motion of the frame after the collision.

SET UP: Use the free-body diagram in Figure 8.82a for the frame when it hangs at rest on the end of the spring to find the force constant *k* of the spring. Let *s* be the amount the spring is stretched.

EXECUTE: $\Sigma F_y = ma_y$ gives $-mg + ks = 0$. $k = \dfrac{mg}{s} = \dfrac{(0.150\text{ kg})(9.80\text{ m/s}^2)}{0.070\text{ m}} = 21.0\text{ N/m}$.

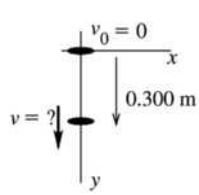

Figure 8.82b

SET UP: Next find the speed of the putty when it reaches the frame. The putty falls with acceleration $a = g$, downward (see Figure 8.82b).

© Copyright 2012 Pearson Education, Inc. All rights reserved. This material is protected under all copyright laws as they currently exist. No portion of this material may be reproduced, in any form or by any means, without permission in writing from the publisher.

$v_0 = 0$, $y - y_0 = 0.300$ m, $a = +9.80$ m/s^2, and we want to find v. The constant-acceleration $v^2 = v_0^2 + 2a(y - y_0)$ applies to this motion.

EXECUTE: $v = \sqrt{2a(y - y_0)} = \sqrt{2(9.80 \text{ m/s}^2)(0.300 \text{ m})} = 2.425$ m/s.

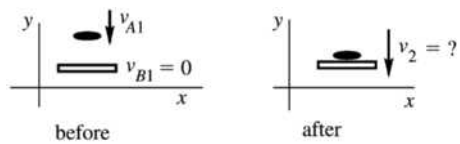

Figure 8.82c

SET UP: Apply conservation of momentum to the collision between the putty (A) and the frame (B). See Figure 8.82c.

P_y is conserved, so $-m_A v_{A1} = -(m_A + m_B)v_2$.

EXECUTE: $v_2 = \left(\dfrac{m_A}{m_A + m_B}\right)v_{A1} = \left(\dfrac{0.200 \text{ kg}}{0.350 \text{ kg}}\right)(2.425 \text{ m/s}) = 1.386$ m/s.

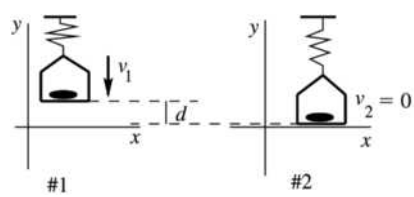

Figure 8.82d

SET UP: Apply conservation of energy to the motion of the frame on the end of the spring after the collision. Let point 1 be just after the putty strikes and point 2 be when the frame has its maximum downward displacement. Let d be the amount the frame moves downward (see Figure 8.82d).

When the frame is at position 1 the spring is stretched a distance $x_1 = 0.070$ m. When the frame is at position 2 the spring is stretched a distance $x_2 = 0.070 \text{ m} + d$. Use coordinates with the y-direction upward and $y = 0$ at the lowest point reached by the frame, so that $y_1 = d$ and $y_2 = 0$. Work is done on the frame by gravity and by the spring force, so $W_{\text{other}} = 0$, and $U = U_{\text{el}} + U_{\text{gravity}}$.

EXECUTE: $K_1 + U_1 + W_{\text{other}} = K_2 + U_2$. $W_{\text{other}} = 0$.

$K_1 = \frac{1}{2}mv_1^2 = \frac{1}{2}(0.350 \text{ kg})(1.386 \text{ m/s})^2 = 0.3362$ J.

$U_1 = U_{1,\text{el}} + U_{1,\text{grav}} = \frac{1}{2}kx_1^2 + mgy_1 = \frac{1}{2}(21.0 \text{ N/m})(0.070 \text{ m})^2 + (0.350 \text{ kg})(9.80 \text{ m/s}^2)d$.

$U_1 = 0.05145 \text{ J} + (3.43 \text{ N})d$. $U_2 = U_{2,\text{el}} + U_{2,\text{grav}} = \frac{1}{2}kx_2^2 + mgy_2 = \frac{1}{2}(21.0 \text{ N/m})(0.070 \text{ m} + d)^2$.

$U_2 = 0.05145 \text{ J} + (1.47 \text{ N})d + (10.5 \text{ N/m})d^2$. Thus

$0.3362 \text{ J} + 0.05145 \text{ J} + (3.43 \text{ N})d = 0.05145 \text{ J} + (1.47 \text{ N})d + (10.5 \text{ N/m})d^2$.

$(10.5 \text{ N/m})d^2 - (1.96 \text{ N})d - 0.3362 \text{ J} = 0$.

$d = \dfrac{1.96 \pm \sqrt{(1.96)^2 - 4(10.5)(-0.3362)}}{21.0}$ m $= 0.09333 \text{ m} \pm 0.2018$ m. The solution we want is a positive (downward) distance, so $d = 0.09333 \text{ m} + 0.2018 \text{ m} = 0.295$ m.

EVALUATE: The collision is inelastic and mechanical energy is lost. Thus the decrease in gravitational potential energy is *not* equal to the increase in potential energy stored in the spring.

© Copyright 2012 Pearson Education, Inc. All rights reserved. This material is protected under all copyright laws as they currently exist. No portion of this material may be reproduced, in any form or by any means, without permission in writing from the publisher.

8.83. **IDENTIFY:** Apply conservation of momentum to the collision and conservation of energy to the motion after the collision.

SET UP: Let $+x$ be to the right. The total mass is $m = m_{\text{bullet}} + m_{\text{block}} = 1.00$ kg. The spring has force constant $k = \dfrac{|F|}{|x|} = \dfrac{0.750\text{ N}}{0.250\times10^{-2}\text{ m}} = 300$ N/m. Let V be the velocity of the block just after impact.

EXECUTE: **(a)** Conservation of energy for the motion after the collision gives $K_1 = U_{\text{el2}}$. $\frac{1}{2}mV^2 = \frac{1}{2}kx^2$ and

$$V = x\sqrt{\frac{k}{m}} = (0.150\text{ m})\sqrt{\frac{300\text{ N/m}}{1.00\text{ kg}}} = 2.60\text{ m/s}.$$

(b) Conservation of momentum applied to the collision gives $m_{\text{bullet}}v_1 = mV$.

$$v_1 = \frac{mV}{m_{\text{bullet}}} = \frac{(1.00\text{ kg})(2.60\text{ m/s})}{8.00\times10^{-3}\text{ kg}} = 325\text{ m/s}.$$

EVALUATE: The initial kinetic energy of the bullet is 422 J. The energy stored in the spring at maximum compression is 3.38 J. Most of the initial mechanical energy of the bullet is dissipated in the collision.

8.84. **IDENTIFY:** The horizontal components of momentum of the system of bullet plus stone are conserved. The collision is elastic if $K_1 = K_2$.

SET UP: Let A be the bullet and B be the stone.

(a)

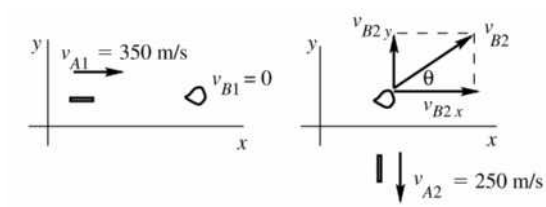

Figure 8.84

EXECUTE: P_x is conserved so $m_Av_{A1x} + m_Bv_{B1x} = m_Av_{A2x} + m_Bv_{B2x}$.

$m_Av_{A1} = m_Bv_{B2x}$.

$$v_{B2x} = \left(\frac{m_A}{m_B}\right)v_{A1} = \left(\frac{6.00\times10^{-3}\text{ kg}}{0.100\text{ kg}}\right)(350\text{ m/s}) = 21.0\text{ m/s}$$

P_y is conserved so $m_Av_{A1y} + m_Bv_{B1y} = m_Av_{A2y} + m_Bv_{B2y}$.

$0 = -m_Av_{A2} + m_Bv_{B2y}$.

$$v_{B2y} = \left(\frac{m_A}{m_B}\right)v_{A2} = \left(\frac{6.00\times10^{-3}\text{ kg}}{0.100\text{ kg}}\right)(250\text{ m/s}) = 15.0\text{ m/s}.$$

$$v_{B2} = \sqrt{v_{B2x}^2 + v_{B2y}^2} = \sqrt{(21.0\text{ m/s})^2 + (15.0\text{ m/s})^2} = 25.8\text{ m/s}.$$

$\tan\theta = \dfrac{v_{B2y}}{v_{B2x}} = \dfrac{15.0\text{ m/s}}{21.0\text{ m/s}} = 0.7143;\ \theta = 35.5°$ (defined in the sketch).

(b) To answer this question compare K_1 and K_2 for the system:

$$K_1 = \tfrac{1}{2}m_Av_{A1}^2 + \tfrac{1}{2}m_Bv_{B1}^2 = \tfrac{1}{2}(6.00\times10^{-3}\text{ kg})(350\text{ m/s})^2 = 368\text{ J}.$$

$$K_2 = \tfrac{1}{2}m_Av_{A2}^2 + \tfrac{1}{2}m_Bv_{B2}^2 = \tfrac{1}{2}(6.00\times10^{-3}\text{ kg})(250\text{ m/s})^2 + \tfrac{1}{2}(0.100\text{ kg})(25.8\text{ m/s})^2 = 221\text{ J}.$$

$$\Delta K = K_2 - K_1 = 221\text{ J} - 368\text{ J} = -147\text{ J}.$$

EVALUATE: The kinetic energy of the system decreases by 147 J as a result of the collision; the collision is *not* elastic. Momentum is conserved because $\Sigma \boldsymbol{F}_{\text{ext},x} = 0$ and $\Sigma \boldsymbol{F}_{\text{ext},y} = 0$. But there are internal forces between the bullet and the stone. These forces do negative work that reduces K.

© Copyright 2012 Pearson Education, Inc. All rights reserved. This material is protected under all copyright laws as they currently exist. No portion of this material may be reproduced, in any form or by any means, without permission in writing from the publisher.

8.85. **IDENTIFY:** Apply conservation of momentum to the collision between the two people. Apply conservation of energy to the motion of the stuntman before the collision and to the entwined people after the collision.

SET UP: For the motion of the stuntman, $y_1 - y_2 = 5.0$ m. Let v_S be the magnitude of his horizontal velocity just before the collision. Let V be the speed of the entwined people just after the collision. Let d be the distance they slide along the floor.

EXECUTE: **(a)** Motion before the collision: $K_1 + U_1 = K_2 + U_2$. $K_1 = 0$ and $\frac{1}{2}mv_S^2 = mg(y_1 - y_2)$.

$$v_S = \sqrt{2g(y_1 - y_2)} = \sqrt{2(9.80\text{ m/s}^2)(5.0\text{ m})} = 9.90\text{ m/s}.$$

Collision: $m_S v_S = m_{tot}V$. $V = \dfrac{m_S}{m_{tot}}v_S = \left(\dfrac{80.0\text{ kg}}{150.0\text{ kg}}\right)(9.90\text{ m/s}) = 5.28\text{ m/s}.$

(b) Motion after the collision: $K_1 + U_1 + W_{other} = K_2 + U_2$ gives $\frac{1}{2}m_{tot}V^2 - \mu_k m_{tot} gd = 0$.

$$d = \frac{V^2}{2\mu_k g} = \frac{(5.28\text{ m/s})^2}{2(0.250)(9.80\text{ m/s}^2)} = 5.7\text{ m}.$$

EVALUATE: Mechanical energy is dissipated in the inelastic collision, so the kinetic energy just after the collision is less than the initial potential energy of the stuntman.

8.86. **IDENTIFY:** Apply conservation of energy to the motion before and after the collision and apply conservation of momentum to the collision.

SET UP: Let v be the speed of the mass released at the rim just before it strikes the second mass. Let each object have mass m.

EXECUTE: Conservation of energy says $\frac{1}{2}mv^2 = mgR$; $v = \sqrt{2gR}$.

SET UP: This is speed v_1 for the collision. Let v_2 be the speed of the combined object just after the collision.

EXECUTE: Conservation of momentum applied to the collision gives $mv_1 = 2mv_2$ so $v_2 = v_1/2 = \sqrt{gR/2}$.

SET UP: Apply conservation of energy to the motion of the combined object after the collision. Let y_3 be the final height above the bottom of the bowl.

EXECUTE: $\frac{1}{2}(2m)v_2^2 = (2m)gy_3$.

$$y_3 = \frac{v_2^2}{2g} = \frac{1}{2g}\left(\frac{gR}{2}\right) = R/4.$$

EVALUATE: Mechanical energy is lost in the collision, so the final gravitational potential energy is less than the initial gravitational potential energy.

8.87. **IDENTIFY:** Eqs. 8.24 and 8.25 give the outcome of the elastic collision. Apply conservation of energy to the motion of the block after the collision.

SET UP: Object B is the block, initially at rest. If L is the length of the wire and θ is the angle it makes with the vertical, the height of the block is $y = L(1 - \cos\theta)$. Initially, $y_1 = 0$.

EXECUTE: Eq. 8.25 gives $v_B = \left(\dfrac{2m_A}{m_A + m_B}\right)v_A = \left(\dfrac{2M}{M + 3M}\right)(4.00\text{ m/s}) = 2.00\text{ m/s}.$

Conservation of energy gives $\frac{1}{2}m_B v_B^2 = m_B gL(1 - \cos\theta)$.

$$\cos\theta = 1 - \frac{v_B^2}{2gL} = 1 - \frac{(2.00\text{ m/s})^2}{2(9.80\text{ m/s}^2)(0.500\text{ m})} = 0.5918, \text{ which gives } \theta = 53.7°.$$

EVALUATE: Only a portion of the initial kinetic energy of the ball is transferred to the block in the collision.

8.88. **IDENTIFY:** Apply conservation of energy to the motion before and after the collision. Apply conservation of momentum to the collision.

SET UP: First consider the motion after the collision. The combined object has mass $m_{tot} = 25.0$ kg. Apply $\Sigma\vec{F} = m\vec{a}$ to the object at the top of the circular loop, where the object has speed v_3. The acceleration is $a_{rad} = v_3^2/R$, downward.

© Copyright 2012 Pearson Education, Inc. All rights reserved. This material is protected under all copyright laws as they currently exist. No portion of this material may be reproduced, in any form or by any means, without permission in writing from the publisher.

EXECUTE: $T + mg = m\dfrac{v_3^2}{R}$.

The minimum speed v_3 for the object not to fall out of the circle is given by setting $T = 0$. This gives $v_3 = \sqrt{Rg}$, where $R = 3.50$ m.

SET UP: Next, use conservation of energy with point 2 at the bottom of the loop and point 3 at the top of the loop. Take $y = 0$ at point 2. Only gravity does work, so $K_2 + U_2 = K_3 + U_3$

EXECUTE: $\frac{1}{2}m_{\text{tot}}v_2^2 = \frac{1}{2}m_{\text{tot}}v_3^2 + m_{\text{tot}}g(2R)$.

Use $v_3 = \sqrt{Rg}$ and solve for v_2: $v_2 = \sqrt{5gR} = 13.1$ m/s.

SET UP: Now apply conservation of momentum to the collision between the dart and the sphere. Let v_1 be the speed of the dart before the collision.

EXECUTE: $(5.00\text{ kg})v_1 = (25.0\text{ kg})(13.1\text{ m/s})$.

$v_1 = 65.5$ m/s.

EVALUATE: The collision is inelastic and mechanical energy is removed from the system by the negative work done by the forces between the dart and the sphere.

8.89.

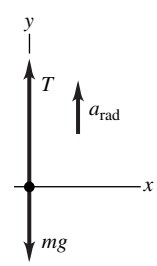

Figure 8.89

IDENTIFY: Use Eq. 8.25 to find the speed of the hanging ball just after the collision. Apply $\Sigma\vec{F} = m\vec{a}$ to find the tension in the wire. After the collision the hanging ball moves in an arc of a circle with radius $R = 1.35$ m and acceleration $a_{\text{rad}} = v^2/R$.

SET UP: Let A be the 2.00 kg ball and B be the 8.00 kg ball. For applying $\Sigma\vec{F} = m\vec{a}$ to the hanging ball, let $+y$ be upward, since $\vec{a}_{\text{rad}}$ is upward. The free-body force diagram for the 8.00 kg ball is given in Figure 8.89.

EXECUTE: $v_{B2x} = \left(\dfrac{2m_A}{m_A + m_B}\right)v_{A1x} = \left(\dfrac{2[2.00\text{kg}]}{2.00\text{ kg} + 8.00\text{ kg}}\right)(5.00\text{ m/s}) = 2.00$ m/s. Just after the collision the 8.00 kg ball has speed $v = 2.00$ m/s. Using the free-body diagram, $\Sigma F_y = ma_y$ gives $T - mg = ma_{\text{rad}}$.

$$T = m\left(g + \frac{v^2}{R}\right) = (8.00\text{ kg})\left(9.80\text{ m/s}^2 + \frac{[2.00\text{ m/s}]^2}{1.35\text{ m}}\right) = 102\text{ N}.$$

EVALUATE: The tension before the collision is the weight of the ball, 78.4 N. Just after the collision, when the ball has started to move, the tension is greater than this.

8.90. **IDENTIFY:** The momentum during the explosion is conserved, but kinetic energy is created from the energy released by the exploding fuel or powder.

SET UP: Call the fragments A and B, with $m_A = 2.0$ kg and $m_B = 5.0$ kg. After the explosion fragment A moves in the $+x$-direction with speed v_A and fragment B moves in the $-x$-direction with speed v_B. Momentum conservation gives $P_1 = P_2$.

© Copyright 2012 Pearson Education, Inc. All rights reserved. This material is protected under all copyright laws as they currently exist. No portion of this material may be reproduced, in any form or by any means, without permission in writing from the publisher.

SOLVE: From momentum conservation, we have $P_{1x} = P_{2x}$, so $0 = m_A v_A + m_B(-v_B)$, which gives $v_A = \left(\frac{m_B}{m_A}\right)v_B = \left(\frac{5.0\text{ kg}}{2.0\text{ kg}}\right)v_B = 2.5v_B$. The ratio of the kinetic energies is

$$\frac{K_A}{K_B} = \frac{\frac{1}{2}m_A v_A^2}{\frac{1}{2}m_B v_B^2} = \frac{\frac{1}{2}(2.0\text{ kg})(2.5v_B)^2}{\frac{1}{2}(5.0\text{ kg})v_B^2} = \frac{12.5}{5.0} = 2.5.$$ Since $K_A = 100$ J, we have $K_B = 250$ J.

EVALUATE: In an explosion the lighter fragment receives more of the liberated energy, but both fragments receive the same amount of momentum.

8.91. **IDENTIFY:** Apply conservation of momentum to the collision between the bullet and the block and apply conservation of energy to the motion of the block after the collision.

(a)

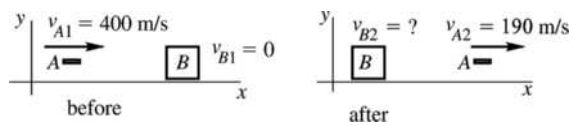

Figure 8.91a

SET UP: For the collision between the bullet and the block, let object A be the bullet and object B be the block. Apply momentum conservation to find the speed v_{B2} of the block just after the collision (see Figure 8.91a).

EXECUTE: P_x is conserved so $m_A v_{A1x} + m_B v_{B1x} = m_A v_{A2x} + m_B v_{B2x}$. $m_A v_{A1} = m_A v_{A2} + m_B v_{B2x}$.

$$v_{B2x} = \frac{m_A(v_{A1} - v_{A2})}{m_B} = \frac{4.00\times10^{-3}\text{ kg}(400\text{ m/s} - 190\text{ m/s})}{0.800\text{ kg}} = 1.05\text{ m/s}.$$

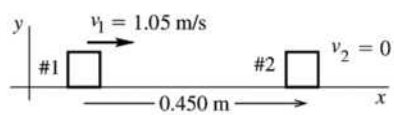

Figure 8.91b

SET UP: For the motion of the block after the collision, let point 1 in the motion be just after the collision, where the block has the speed 1.05 m/s calculated above, and let point 2 be where the block has come to rest (see Figure 8.91b).

$K_1 + U_1 + W_{\text{other}} = K_2 + U_2$.

EXECUTE: Work is done on the block by friction, so $W_{\text{other}} = W_f$.

$W_{\text{other}} = W_f = (f_k \cos\phi)s = -f_k s = -\mu_k mgs$, where $s = 0.450$ m. $U_1 = 0$, $U_2 = 0$, $K_1 = \frac{1}{2}mv_1^2$, $K_2 = 0$ (the block has come to rest). Thus $\frac{1}{2}mv_1^2 - \mu_k mgs = 0$. Therefore $\mu_k = \frac{v_1^2}{2gs} = \frac{(1.05\text{ m/s})^2}{2(9.80\text{ m/s}^2)(0.450\text{ m})} = 0.125$.

(b) For the bullet, $K_1 = \frac{1}{2}mv_1^2 = \frac{1}{2}(4.00\times10^{-3}\text{ kg})(400\text{ m/s})^2 = 320$ J and $K_2 = \frac{1}{2}mv_2^2 = \frac{1}{2}(4.00\times10^{-3}\text{ kg})(190\text{ m/s})^2 = 72.2$ J. $\Delta K = K_2 - K_1 = 72.2\text{ J} - 320\text{ J} = -248$ J. The kinetic energy of the bullet decreases by 248 J.

(c) Immediately after the collision the speed of the block is 1.05 m/s, so its kinetic energy is $K = \frac{1}{2}mv^2 = \frac{1}{2}(0.800\text{ kg})(1.05\text{ m/s})^2 = 0.441$ J.

EVALUATE: The collision is highly inelastic. The bullet loses 248 J of kinetic energy but only 0.441 J is gained by the block. But momentum is conserved in the collision. All the momentum lost by the bullet is gained by the block.

© Copyright 2012 Pearson Education, Inc. All rights reserved. This material is protected under all copyright laws as they currently exist. No portion of this material may be reproduced, in any form or by any means, without permission in writing from the publisher.

8.92. **IDENTIFY:** Apply conservation of momentum to the collision and conservation of energy to the motion of the block after the collision.

SET UP: Let $+x$ be to the right. Let the bullet be A and the block be B. Let V be the velocity of the block just after the collision.

EXECUTE: *Motion of block after the collision*: $K_1 = U_{\text{grav2}}$. $\frac{1}{2}m_B V^2 = m_B gh$.

$$V = \sqrt{2gh} = \sqrt{2(9.80\text{ m/s}^2)(0.38\times10^{-2}\text{ m})} = 0.273\text{ m/s}.$$

Collision: $v_{B2} = 0.273$ m/s. $P_{1x} = P_{2x}$ gives $m_A v_{A1} = m_A v_{A2} + m_B v_{B2}$.

$$v_{A2} = \frac{m_A v_{A1} - m_B v_{B2}}{m_A} = \frac{(5.00\times10^{-3}\text{ kg})(450\text{ m/s}) - (1.00\text{ kg})(0.273\text{ m/s})}{5.00\times10^{-3}\text{ kg}} = 395\text{ m/s}.$$

EVALUATE: We assume the block moves very little during the time it takes the bullet to pass through it.

8.93. **IDENTIFY:** Eqs. 8.24 and 8.25 give the outcome of the elastic collision. The value of M where the kinetic energy loss K_{loss} of the neutron is a maximum satisfies $dK_{\text{loss}}/dM = 0$.

SET UP: Let object A be the neutron and object B be the nucleus. Let the initial speed of the neutron be v_{A1}. All motion is along the x-axis. $K_0 = \frac{1}{2}mv_{A1}^2$.

EXECUTE: **(a)** $v_{A2} = \dfrac{m-M}{m+M}v_{A1}$.

$$K_{\text{loss}} = \tfrac{1}{2}mv_{A1}^2 - \tfrac{1}{2}mv_{A2}^2 = \tfrac{1}{2}m\left(1-\left[\frac{m-M}{m+M}\right]^2\right)v_{A1}^2 = \frac{2m^2M}{(M+m)^2}v_{A1}^2 = \frac{4K_0mM}{(M+m)^2},$$ as was to be shown.

(b) $\dfrac{dK_{\text{loss}}}{dM} = 4K_0m\left[\dfrac{1}{(M+m)^2} - \dfrac{2M}{(M+m)^3}\right] = 0$. $\dfrac{2M}{M+m} = 1$ and $M = m$. The incident neutron loses the most kinetic energy when the target has the same mass as the neutron.

(c) When $m_A = m_B$, Eq. 8.24 says $v_{A2} = 0$. The final speed of the neutron is zero and the neutron loses all of its kinetic energy.

EVALUATE: When $M >> m$, $v_{A2x} \approx -v_{A1x}$ and the neutron rebounds with speed almost equal to its initial speed. In this case very little kinetic energy is lost; $K_{\text{loss}} = 4K_0m/M$, which is very small.

8.94. **IDENTIFY:** Eqs. 8.24 and 8.25 give the outcome of the elastic collision.

SET UP: Let all the motion be along the x axis. $v_{A1x} = v_0$.

EXECUTE: **(a)** $v_{A2x} = \left(\dfrac{m_A - m_B}{m_A + m_B}\right)v_0$ and $v_{B2x} = \left(\dfrac{2m_A}{m_A + m_B}\right)v_0$. $K_1 = \frac{1}{2}m_A v_0^2$.

$$K_{A2} = \tfrac{1}{2}m_A v_{A2x}^2 = \tfrac{1}{2}m_A\left(\frac{m_A - m_B}{m_A + m_B}\right)^2 v_0^2 = \left(\frac{m_A - m_B}{m_A + m_B}\right)^2 K_1 \text{ and } \frac{K_{A2}}{K_1} = \left(\frac{m_A - m_B}{m_A + m_B}\right)^2.$$

$$K_{B2} = \tfrac{1}{2}m_B v_{B2x}^2 = \tfrac{1}{2}m_B\left(\frac{2m_A}{m_A + m_B}\right)^2 v_0^2 = \frac{4m_Am_B}{(m_A + m_B)^2}K_1 \text{ and } \frac{K_{B2}}{K_1} = \frac{4m_Am_B}{(m_A + m_B)^2}.$$

(b) (i) For $m_A = m_B$, $\dfrac{K_{A2}}{K_1} = 0$ and $\dfrac{K_{B2}}{K_1} = 1$. (ii) For $m_A = 5m_B$, $\dfrac{K_{A2}}{K_1} = \dfrac{4}{9}$ and $\dfrac{K_{B2}}{K_1} = \dfrac{5}{9}$.

(c) Equal sharing of the kinetic energy means $\dfrac{K_{A2}}{K_1} = \dfrac{K_{B2}}{K_1} = \dfrac{1}{2}$. $\left(\dfrac{m_A - m_B}{m_A + m_B}\right)^2 = \dfrac{1}{2}$.

$2m_A^2 + 2m_B^2 - 4m_Am_B = m_A^2 + 2m_Am_B + m_B^2$. $m_A^2 - 6m_Am_B + m_B^2 = 0$. The quadratic formula gives $\dfrac{m_A}{m_B} = 5.83$ or $\dfrac{m_A}{m_B} = 0.172$. We can also verify that these values give $\dfrac{K_{B2}}{K_1} = \dfrac{1}{2}$.

EVALUATE: When $m_A << m_B$ or when $m_A >> m_B$, object A retains almost all of the original kinetic energy.

© Copyright 2012 Pearson Education, Inc. All rights reserved. This material is protected under all copyright laws as they currently exist. No portion of this material may be reproduced, in any form or by any means, without permission in writing from the publisher.

8.95. **IDENTIFY:** Apply conservation of energy to the motion of the package before the collision and apply conservation of the horizontal component of momentum to the collision.

(a) SET UP: Apply conservation of energy to the motion of the package from point 1 as it leaves the chute to point 2 just before it lands in the cart. Take $y = 0$ at point 2, so $y_1 = 4.00$ m. Only gravity does work, so

$$K_1 + U_1 = K_2 + U_2.$$

EXECUTE: $\frac{1}{2}mv_1^2 + mgy_1 = \frac{1}{2}mv_2^2.$

$v_2 = \sqrt{v_1^2 + 2gy_1} = 9.35$ m/s.

(b) SET UP: In the collision between the package and the cart, momentum is conserved in the horizontal direction. (But not in the vertical direction, due to the vertical force the floor exerts on the cart.) Take $+x$ to be to the right. Let A be the package and B be the cart.

EXECUTE: P_x is constant gives $m_A v_{A1x} + m_B v_{B1x} = (m_A + m_B)v_{2x}.$

$v_{B1x} = -5.00$ m/s.

$v_{A1x} = (3.00 \text{ m/s})\cos 37.0°.$ (The horizontal velocity of the package is constant during its free fall.)

Solving for v_{2x} gives $v_{2x} = -3.29$ m/s. The cart is moving to the left at 3.29 m/s after the package lands in it.

EVALUATE: The cart is slowed by its collision with the package, whose horizontal component of momentum is in the opposite direction to the motion of the cart.

8.96. **IDENTIFY:** Eqs. 8.24, 8.25 and 8.27 give the outcome of the elastic collision.

SET UP: The blue puck is object A and the red puck is object B. Let $+x$ be the direction of the initial motion of A. $v_{A1x} = 0.200$ m/s, $v_{A2x} = 0.050$ m/s and $v_{B1x} = 0$

EXECUTE: **(a)** Eq. 8.27 gives $v_{B2x} = v_{A2x} - v_{B1x} + v_{A1x} = 0.250$ m/s.

(b) Eq. 8.25 gives $m_B = m_A\left(2\frac{v_{A1x}}{v_{B2x}} - 1\right) = (0.0400 \text{ kg})\left(2\left[\frac{0.200 \text{ m/s}}{0.250 \text{ m/s}}\right] - 1\right) = 0.024$ kg.

EVALUATE: We can verify that our results give $K_1 = K_2$ and $P_{1x} = P_{2x}$, as required in an elastic collision.

8.97. **IDENTIFY:** Apply conservation of momentum to the system consisting of Jack, Jill and the crate. The speed of Jack or Jill relative to the ground will be different from 4.00 m/s.

SET UP: Use an inertial coordinate system attached to the ground. Let $+x$ be the direction in which the people jump. Let Jack be object A, Jill be B and the crate be C.

EXECUTE: **(a)** If the final speed of the crate is v, $v_{C2x} = -v$, and $v_{A2x} = v_{B2x} = 4.00 \text{ m/s} - v$. $P_{2x} = P_{1x}$ gives $m_A v_{A2x} + m_B v_{Bx2} + m_C v_{Cx2} = 0.$

$(75.0 \text{ kg})(4.00 \text{ m/s} - v) + (45.0 \text{ kg})(4.00 \text{ m/s} - v) + (15.0 \text{ kg})(-v) = 0$ and

$$v = \frac{(75.0 \text{ kg} + 45.0 \text{ kg})(4.00 \text{ m/s})}{75.0 \text{ kg} + 45.0 \text{ kg} + 15.0 \text{ kg}} = 3.56 \text{ m/s}.$$

(b) Let v' be the speed of the crate after Jack jumps. Apply momentum conservation to Jack jumping:

$(75.0 \text{ kg})(4.00 \text{ m/s} - v') + (60.0 \text{ kg})(-v') = 0$ and $v' = \frac{(75.0 \text{ kg})(4.00 \text{ m/s})}{135.0 \text{ kg}} = 2.22$ m/s. Then apply momentum conservation to Jill jumping, with v being the final speed of the crate: $P_{1x} = P_{2x}$ gives $(60.0 \text{ kg})(-v') = (45.0 \text{ kg})(4.00 \text{ m/s} - v) + (15.0 \text{ kg})(-v).$

$$v = \frac{(45.0 \text{ kg})(4.00 \text{ m/s}) + (60.0 \text{ kg})(2.22 \text{ m/s})}{60.0 \text{ kg}} = 5.22 \text{ m/s}.$$

(c) Repeat the calculation in (b), but now with Jill jumping first.

Jill jumps: $(45.0 \text{ kg})(4.00 \text{ m/s} - v') + (90.0 \text{ kg})(-v') = 0$ and $v' = 1.33$ m/s.

Jack jumps: $(90.0 \text{ kg})(-v') = (75.0 \text{ kg})(4.00 \text{ m/s} - v) + (15.0 \text{ kg})(-v).$

$$v = \frac{(75.0 \text{ kg})(4.00 \text{ m/s}) + (90.0 \text{ kg})(1.33 \text{ m/s})}{90.0 \text{ kg}} = 4.66 \text{ m/s}.$$

© Copyright 2012 Pearson Education, Inc. All rights reserved. This material is protected under all copyright laws as they currently exist. No portion of this material may be reproduced, in any form or by any means, without permission in writing from the publisher.

EVALUATE: The final speed of the crate is greater when Jack jumps first, then Jill. In this case Jack leaves with a speed of 1.78 m/s relative to the ground, whereas when they both jump simultaneously Jack and Jill each leave with a speed of only 0.44 m/s relative to the ground.

8.98. **IDENTIFY:** Eq. 8.27 describes the elastic collision, with x replaced by y. Speed and height are related by conservation of energy.

SET UP: Let $+y$ be upward. Let A be the large ball and B be the small ball, so $v_{B1y} = -v$ and $v_{A1y} = +v$. If the large ball has much greater mass than the small ball its speed is changed very little in the collision and $v_{A2y} = +v$.

EXECUTE: **(a)** $v_{B2y} - v_{A2y} = -(v_{B1y} - v_{A1y})$ gives $v_{B2y} = +v_{A2y} - v_{B1y} + v_{A1y} = v - (-v) + v = +3v$. The small ball moves upward with speed $3v$ after the collision.

(b) Let h_1 be the height the small ball fell before the collision. Conservation of energy applied to the motion from the release point to the floor gives $U_1 = K_2$ and $mgh_1 = \frac{1}{2}mv^2$. $h_1 = \dfrac{v^2}{2g}$. Conservation of energy applied to the motion of the small ball from immediately after the collision to its maximum height h_2 (rebound distance) gives $K_1 = U_2$ and $\frac{1}{2}m(3v)^2 = mgh_2$. $h_2 = \dfrac{9v^2}{2g} = 9h_1$. The ball's rebound distance is nine times the distance it fell.

EVALUATE: The mechanical energy gained by the small ball comes from the energy of the large ball. But since the large ball's mass is much larger it can give up this energy with very little decrease in speed.

8.99.

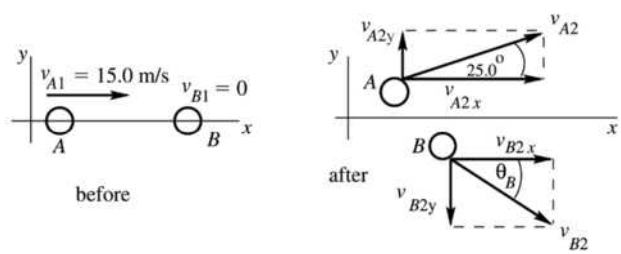

Figure 8.99

IDENTIFY and **SET UP:**

P_x and P_y are conserved in the collision since there is no external horizontal force.

The collision is elastic, so $25.0° + \theta_B = 90°$, so that $\theta_B = 65.0°$. (A and B move off in perpendicular directions.)

EXECUTE: P_x is conserved so $m_A v_{A1x} + m_B v_{B1x} = m_A v_{A2x} + m_B v_{B2x}$.

But $m_A = m_B$ so $v_{A1} = v_{A2}\cos 25.0° + v_{B2}\cos 65.0°$.

P_y is conserved so $m_A v_{A1y} + m_B v_{B1y} = m_A v_{A2y} + m_B v_{B2y}$.

$0 = v_{A2y} + v_{B2y}$.

$0 = v_{A2}\sin 25.0° - v_{B2}\sin 65.0°$.

$v_{B2} = (\sin 25.0°/\sin 65.0°)v_{A2}$.

This result in the first equation gives $v_{A1} = v_{A2}\cos 25.0° + \left(\dfrac{\sin 25.0°\cos 65.0°}{\sin 65.0°}\right)v_{A2}$.

$v_{A1} = 1.103v_{A2}$.

$v_{A2} = v_{A1}/1.103 = (15.0\text{ m/s})/1.103 = 13.6\text{ m/s}$.

And then $v_{B2} = (\sin 25.0°/\sin 65.0°)(13.6\text{ m/s}) = 6.34\text{ m/s}$.

EVALUATE: We can use our numerical results to show that $K_1 = K_2$ and that $P_{1x} = P_{2x}$ and $P_{1y} = P_{2y}$.

© Copyright 2012 Pearson Education, Inc. All rights reserved. This material is protected under all copyright laws as they currently exist. No portion of this material may be reproduced, in any form or by any means, without permission in writing from the publisher.

8.100. **IDENTIFY:** Momentum is conserved in the explosion. The total kinetic energy of the two fragments is Q.
SET UP: Let the final speed of the two fragments be v_A and v_B. They must move in opposite directions after the explosion.
EXECUTE: **(a)** Since the initial momentum of the system is zero, conservation of momentum says

$m_A v_A = m_B v_B$ and $v_B = \left(\frac{m_A}{m_B}\right)v_A$. $K_A + K_B = Q$ gives $\frac{1}{2}m_A v_A^2 + \frac{1}{2}m_B\left(\frac{m_A}{m_B}\right)^2 v_A^2 = Q$. $\frac{1}{2}m_A v_A^2\left(1+\frac{m_A}{m_B}\right) = Q$.

$$K_A = \frac{Q}{1+m_A/m_B} = \left(\frac{m_B}{m_A+m_B}\right)Q. \quad K_B = Q - K_A = Q\left(1-\frac{m_B}{m_A+m_B}\right) = \left(\frac{m_A}{m_A+m_B}\right)Q.$$

(b) If $m_B = 4m_A$, then $K_A = \frac{4}{5}Q$ and $K_B = \frac{1}{5}Q$. The lighter fragment gets 80% of the energy that is released.

EVALUATE: If $m_A = m_B$ the fragments share the energy equally. In the limit that $m_B >> m_A$, the lighter fragment gets almost all of the released energy.

8.101. **IDENTIFY:** Apply conservation of momentum to the system of the neutron and its decay products.
SET UP: Let the proton be moving in the $+x$ direction with speed v_p after the decay. The initial momentum of the neutron is zero, so to conserve momentum the electron must be moving in the $-x$ direction after the decay. Let the speed of the electron be v_e.

EXECUTE: $P_{1x} = P_{2x}$ gives $0 = m_\text{p}v_\text{p} - m_\text{e}v_\text{e}$ and $v_\text{e} = \left(\frac{m_\text{p}}{m_\text{e}}\right)v_\text{p}$. The total kinetic energy after the decay is

$$K_\text{tot} = \tfrac{1}{2}m_\text{e}v_\text{e}^2 + \tfrac{1}{2}m_\text{p}v_\text{p}^2 = \tfrac{1}{2}m_\text{e}\left(\frac{m_\text{p}}{m_\text{e}}\right)^2 v_\text{p}^2 + \tfrac{1}{2}m_\text{p}v_\text{p}^2 = \tfrac{1}{2}m_\text{p}v_\text{p}^2\left(1+\frac{m_\text{p}}{m_\text{e}}\right).$$

Thus, $\frac{K_\text{p}}{K_\text{tot}} = \frac{1}{1+m_\text{p}/m_\text{e}} = \frac{1}{1+1836} = 5.44\times10^{-4} = 0.0544\%$.

EVALUATE: Most of the released energy goes to the electron, since it is much lighter than the proton.

8.102. **IDENTIFY:** Momentum is conserved in the decay. The results of Problem 8.100 give the kinetic energy of each fragment.
SET UP: Let A be the alpha particle and let B be the radium nucleus, so $m_A/m_B = 0.0176$. $Q = 6.54\times10^{-13}$ J.

EXECUTE: $K_A = \frac{Q}{1+m_A/m_B} = \frac{6.54\times10^{-13}\text{ J}}{1+0.0176} = 6.43\times10^{-13}$ J and $K_B = 0.11\times10^{-13}$ J.

EVALUATE: The lighter particle receives most of the released energy.

8.103. **IDENTIFY:** The momentum of the system is conserved.
SET UP: Let $+x$ be to the right. $P_{1x} = 0$. $p_{\text{e}x}$, $p_{\text{n}x}$ and $p_{\text{an}x}$ are the momenta of the electron, polonium nucleus and antineutrino, respectively.
EXECUTE: $P_{1x} = P_{2x}$ gives $p_{\text{e}x} + p_{\text{n}x} + p_{\text{an}x} = 0$. $p_{\text{an}x} = -(p_{\text{e}x} + p_{\text{n}x})$.

$p_{\text{an}x} = -(5.60\times10^{-22}\text{ kg}\cdot\text{m/s} + [3.50\times10^{-25}\text{ kg}][-1.14\times10^{3}\text{ m/s}]) = -1.61\times10^{-22}\text{ kg}\cdot\text{m/s}$.

The antineutrino has momentum to the left with magnitude $1.61\times10^{-22}\text{ kg}\cdot\text{m/s}$.

EVALUATE: The antineutrino interacts very weakly with matter and most easily shows its presence by the momentum it carries away.

8.104. **IDENTIFY:** Since there is no friction, the horizontal component of momentum of the system of Jonathan, Jane and the sleigh is conserved.
SET UP: Let $+x$ be to the right. $w_A = 800$ N, $w_B = 600$ N and $w_C = 1000$ N.
EXECUTE: $P_{1x} = P_{2x}$ gives $0 = m_A v_{A2x} + m_B v_{B2x} + m_C v_{C2x}$.

$$v_{C2x} = -\frac{m_A v_{A2x} + m_B v_{B2x}}{m_C} = -\frac{w_A v_{A2x} + w_B v_{B2x}}{w_C}.$$

$$v_{C2x} = -\frac{(800\text{ N})(-[5.00\text{ m/s}]\cos30.0°) + (600\text{ N})(+[7.00\text{ m/s}]\cos36.9°)}{1000\text{ N}} = 0.105\text{ m/s}.$$

© Copyright 2012 Pearson Education, Inc. All rights reserved. This material is protected under all copyright laws as they currently exist. No portion of this material may be reproduced, in any form or by any means, without permission in writing from the publisher.

The sleigh's velocity is 0.105 m/s, to the right.

EVALUATE: The vertical component of the momentum of the system consisting of the two people and the sleigh is not conserved, because of the net force exerted on the sleigh by the ice while they jump.

8.105. **IDENTIFY:** No net external force acts on the Burt-Ernie-log system, so the center of mass of the system does not move.

SET UP: $x_{\text{cm}} = \dfrac{m_1x_1 + m_2x_2 + m_3x_3}{m_1 + m_2 + m_3}$.

EXECUTE: Use coordinates where the origin is at Burt's end of the log and where $+x$ is toward Ernie, which makes $x_1 = 0$ for Burt initially. The initial coordinate of the center of mass is $x_{\text{cm},1} = \dfrac{(20.0\text{ kg})(1.5\text{ m}) + (40.0\text{ kg})(3.0\text{ m})}{90.0\text{ kg}}$. Let d be the distance the log moves toward Ernie's original position. The final location of the center of mass is $x_{\text{cm},2} = \dfrac{(30.0\text{ kg})d + (1.5\text{ kg} + d)(20.0\text{ kg}) + (40.0\text{ kg})d}{90.0\text{ kg}}$.

The center of mass does not move, so $x_{\text{cm},1} = x_{\text{cm},2}$, which gives $(20.0\text{ kg})(1.5\text{ m}) + (40.0\text{ kg})(3.0\text{ m}) = (30.0\text{ kg})d + (20.0\text{ kg})(1.5\text{ m} + d) + (40.0\text{ kg})d$. Solving for d gives $d = 1.33\text{ m}$.

EVALUATE: Burt, Ernie and the log all move, but the center of mass of the system does not move.

8.106. **IDENTIFY:** There is no net horizontal external force so v_{cm} is constant.

SET UP: Let $+x$ be to the right, with the origin at the initial position of the left-hand end of the canoe. $m_{\text{A}} = 45.0\text{ kg}$, $m_B = 60.0\text{ kg}$. The center of mass of the canoe is at its center.

EXECUTE: Initially, $v_{\text{cm}} = 0$, so the center of mass doesn't move. Initially, $x_{\text{cm1}} = \dfrac{m_Ax_{A1} + m_Bx_{B1}}{m_A + m_B}$. After she walks, $x_{\text{cm2}} = \dfrac{m_Ax_{A2} + m_Bx_{B2}}{m_A + m_B}$. $x_{\text{cm1}} = x_{\text{cm2}}$ gives $m_Ax_{A1} + m_Bx_{B1} = m_Ax_{A2} + m_Bx_{B2}$. She walks to a point 1.00 m from the right-hand end of the canoe, so she is 1.50 m to the right of the center of mass of the canoe and $x_{A2} = x_{B2} + 1.50\text{ m}$.

$$(45.0\text{ kg})(1.00\text{ m}) + (60.0\text{ kg})(2.50\text{ m}) = (45.0\text{ kg})(x_{B2} + 1.50\text{ m}) + (60.0\text{ kg})x_{B2}.$$

$(105.0\text{ kg})x_{B2} = 127.5\text{ kg}\cdot\text{m}$ and $x_{B2} = 1.21\text{ m}$. $x_{B2} - x_{B1} = 1.21\text{ m} - 2.50\text{ m} = -1.29\text{ m}$. The canoe moves 1.29 m to the left.

EVALUATE: When the woman walks to the right, the canoe moves to the left. The woman walks 3.00 m to the right relative to the canoe and the canoe moves 1.29 m to the left, so she moves $3.00\text{ m} - 1.29\text{ m} = 1.71\text{ m}$ to the right relative to the water. Note that this distance is $(60.0\text{ kg}/45.0\text{ kg})(1.29\text{ m})$.

8.107.

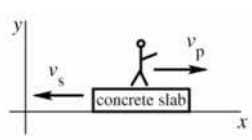

Figure 8.107

IDENTIFY: Take as the system you and the slab. There is no horizontal force, so horizontal momentum is conserved. By Eq. 8.32, since $\vec{P}$ is constant, $\vec{v}_{\text{cm}}$ is constant (for a system of constant mass). Use coordinates fixed to the ice, with the direction you walk as the x-direction. $\vec{v}_{\text{cm}}$ is constant and initially $\vec{v}_{\text{cm}} = 0$.

$$\vec{v}_{\text{cm}} = \frac{m_{\text{p}}\vec{v}_{\text{p}} + m_{\text{s}}\vec{v}_{\text{s}}}{m_{\text{p}} + m_{\text{s}}} = 0.$$

$$m_{\text{p}}\vec{v}_{\text{p}} + m_{\text{s}}\vec{v}_{\text{s}} = 0.$$

$$m_{\text{p}}v_{\text{p}x} + m_{\text{s}}v_{\text{s}x} = 0.$$

$$v_{\text{s}x} = -(m_{\text{p}}/m_{\text{s}})v_{\text{p}x} = -(m_{\text{p}}/5m_{\text{p}})2.00\text{ m/s} = -0.400\text{ m/s}.$$

The slab moves at 0.400 m/s, in the direction opposite to the direction you are walking.

© Copyright 2012 Pearson Education, Inc. All rights reserved. This material is protected under all copyright laws as they currently exist. No portion of this material may be reproduced, in any form or by any means, without permission in writing from the publisher.

EVALUATE: The initial momentum of the system is zero. You gain momentum in the $+x$-direction so the slab gains momentum in the $-x$-direction. The slab exerts a force on you in the $+x$-direction so you exert a force on the slab in the $-x$-direction.

8.108. **IDENTIFY:** Conservation of x and y components of momentum applies to the collision. At the highest point of the trajectory the vertical component of the velocity of the projectile is zero.

SET UP: Let $+y$ be upward and $+x$ be horizontal and to the right. Let the two fragments be A and B, each with mass m. For the projectile before the explosion and the fragments after the explosion. $a_x = 0$, $a_y = -9.80\ \text{m/s}^2$.

EXECUTE: **(a)** $v_y^2 = v_{0y}^2 + 2a_y(y - y_0)$ with $v_y = 0$ gives that the maximum height of the projectile is $h = -\dfrac{v_{0y}^2}{2a_y} = -\dfrac{([80.0\ \text{m/s}]\sin 60.0°)^2}{2(-9.80\ \text{m/s}^2)} = 244.9\ \text{m}$. Just before the explosion the projectile is moving to the right with horizontal velocity $v_x = v_{0x} = v_0 \cos 60.0° = 40.0\ \text{m/s}$. After the explosion $v_{Ax} = 0$ since fragment A falls vertically. Conservation of momentum applied to the explosion gives $(2m)(40.0\ \text{m/s}) = mv_{Bx}$ and $v_{Bx} = 80.0\ \text{m/s}$. Fragment B has zero initial vertical velocity so $y - y_0 = v_{0y}t + \frac{1}{2}a_y t^2$ gives a time of fall of $t = \sqrt{-\dfrac{2h}{a_y}} = \sqrt{-\dfrac{2(244.9\ \text{m})}{-9.80\ \text{m/s}^2}} = 7.07\ \text{s}$. During this time the fragment travels horizontally a distance $(80.0\ \text{m/s})(7.07\ \text{s}) = 566\ \text{m}$. It also took the projectile 7.07 s to travel from launch to maximum height and during this time it travels a horizontal distance of $([80.0\ \text{m/s}]\cos 60.0°)(7.07\ \text{s}) = 283\ \text{m}$. The second fragment lands $283\ \text{m} + 566\ \text{m} = 849\ \text{m}$ from the firing point.

(b) For the explosion, $K_1 = \frac{1}{2}(20.0\ \text{kg})(40.0\ \text{m/s})^2 = 1.60\times10^4\ \text{J}$. $K_2 = \frac{1}{2}(10.0\ \text{kg})(80.0\ \text{m/s})^2 = 3.20\times10^4\ \text{J}$. The energy released in the explosion is $1.60\times10^4\ \text{J}$.

EVALUATE: The kinetic energy of the projectile just after it is launched is $6.40\times10^4\ \text{J}$. We can calculate the speed of each fragment just before it strikes the ground and verify that the total kinetic energy of the fragments just before they strike the ground is $6.40\times10^4\ \text{J} + 1.60\times10^4\ \text{J} = 8.00\times10^4\ \text{J}$. Fragment A has speed 69.3 m/s just before it strikes the ground, and hence has kinetic energy $2.40\times10^4\ \text{J}$. Fragment B has speed $\sqrt{(80.0\ \text{m/s})^2 + (69.3\ \text{m/s})^2} = 105.8\ \text{m/s}$ just before it strikes the ground, and hence has kinetic energy $5.60\times10^4\ \text{J}$. Also, the center of mass of the system has the same horizontal range $R = \dfrac{v_0^2}{g}\sin(2\alpha_0) = 565\ \text{m}$ that the projectile would have had if no explosion had occurred. One fragment lands at $R/2$ so the other, equal mass fragment lands at a distance $3R/2$ from the launch point.

8.109. **IDENTIFY:** The rocket moves in projectile motion before the explosion and its fragments move in projectile motion after the explosion. Apply conservation of energy and conservation of momentum to the explosion.

(a) SET UP: Apply conservation of energy to the explosion. Just before the explosion the rocket is at its maximum height and has zero kinetic energy. Let A be the piece with mass 1.40 kg and B be the piece with mass 0.28 kg. Let v_A and v_B be the speeds of the two pieces immediately after the collision.

EXECUTE: $\frac{1}{2}m_A v_A^2 + \frac{1}{2}m_B v_B^2 = 860\ \text{J}$

SET UP: Since the two fragments reach the ground at the same time, their velocities just after the explosion must be horizontal. The initial momentum of the rocket before the explosion is zero, so after the explosion the pieces must be moving in opposite horizontal directions and have equal magnitude of momentum: $m_A v_A = m_B v_B$.

EXECUTE: Use this to eliminate v_A in the first equation and solve for v_B:

$$\tfrac{1}{2}m_B v_B^2(1 + m_B/m_A) = 860\ \text{J} \quad \text{and} \quad v_B = 71.6\ \text{m/s}.$$

Then $v_A = (m_B/m_A)v_B = 14.3\ \text{m/s}$.

© Copyright 2012 Pearson Education, Inc. All rights reserved. This material is protected under all copyright laws as they currently exist. No portion of this material may be reproduced, in any form or by any means, without permission in writing from the publisher.

(b) SET UP: Use the vertical motion from the maximum height to the ground to find the time it takes the pieces to fall to the ground after the explosion. Take $+y$ downward.

$$v_{0y} = 0,\ \ a_y = +9.80\ \text{m/s}^2,\ \ y - y_0 = 80.0\ \text{m},\ \ t = ?$$

EXECUTE: $y - y_0 = v_{0y}t + \frac{1}{2}a_y t^2$ gives $t = 4.04$ s.

During this time the horizontal distance each piece moves is $x_A = v_A t = 57.8$ m and $x_B = v_B t = 289.1$ m. They move in opposite directions, so they are $x_A + x_B = 347$ m apart when they land.

EVALUATE: Fragment A has more mass so it is moving slower right after the collision, and it travels horizontally a smaller distance as it falls to the ground.

8.110. **IDENTIFY:** Apply conservation of momentum to the explosion. At the highest point of its trajectory the shell is moving horizontally. If one fragment received some upward momentum in the explosion, the other fragment would have had to receive a downward component. Since they each hit the ground at the same time, each must have zero vertical velocity immediately after the explosion.

SET UP: Let $+x$ be horizontal, along the initial direction of motion of the projectile and let $+y$ be upward. At its maximum height the projectile has $v_x = v_0 \cos 55.0° = 86.0$ m/s. Let the heavier fragment be A and the lighter fragment be B. $m_A = 9.00$ kg and $m_B = 3.00$ kg.

EXECUTE: Since fragment A returns to the launch point, immediately after the explosion it has $v_{Ax} = -86.0$ m/s. Conservation of momentum applied to the explosion gives $(12.0\ \text{kg})(86.0\ \text{m/s}) = (9.00\ \text{kg})(-86.0\ \text{m/s}) + (3.00\ \text{kg})v_{Bx}$ and $v_{Bx} = 602$ m/s. The horizontal range of the projectile, if no explosion occurred, would be $R = \dfrac{v_0^2}{g}\sin(2\alpha_0) = 2157$ m. The horizontal distance each fragment travels is proportional to its initial speed and the heavier fragment travels a horizontal distance $R/2 = 1078$ m after the explosion, so the lighter fragment travels a horizontal distance $\left(\dfrac{602\ \text{m}}{86\ \text{m}}\right)(1078\ \text{m}) = 7546$ m from the point of explosion and $1078\ \text{m} + 7546\ \text{m} = 8624$ m from the launch point. The energy released in the explosion is

$K_2 - K_1 = \frac{1}{2}(9.00\ \text{kg})(86.0\ \text{m/s})^2 + \frac{1}{2}(3.00\ \text{kg})(602\ \text{m/s})^2 - \frac{1}{2}(12.0\ \text{kg})(86.0\ \text{m/s})^2 = 5.33\times10^5$ J.

EVALUATE: The center of mass of the system has the same horizontal range $R = 2157$ m as if the explosion didn't occur. This gives $(12.0\ \text{kg})(2157\ \text{m}) = (9.00\ \text{kg})(0) + (3.00\ \text{kg})d$ and $d = 8630$ m, where d is the distance from the launch point to where the lighter fragment lands. This agrees with our calculation.

8.111. **IDENTIFY:** Apply conservation of energy to the motion of the wagon before the collision. After the collision the combined object moves with constant speed on the level ground. In the collision the horizontal component of momentum is conserved.

SET UP: Let the wagon be object A and treat the two people together as object B. Let $+x$ be horizontal and to the right. Let V be the speed of the combined object after the collision.

EXECUTE: **(a)** The speed v_{A1} of the wagon just before the collision is given by conservation of energy applied to the motion of the wagon prior to the collision. $U_1 = K_2$ says $m_A g([50\ \text{m}][\sin 6.0°]) = \frac{1}{2}m_A v_{A1}^2$. $v_{A1} = 10.12$ m/s. $P_{1x} = P_{2x}$ for the collision says $m_A v_{A1} = (m_A + m_B)V$ and $V = \left(\dfrac{300\ \text{kg}}{300\ \text{kg} + 75.0\ \text{kg} + 60.0\ \text{kg}}\right)(10.12\ \text{m/s}) = 6.98$ m/s. In 5.0 s the wagon travels $(6.98\ \text{m/s})(5.0\ \text{s}) = 34.9$ m, and the people will have time to jump out of the wagon before it reaches the edge of the cliff.

(b) For the wagon, $K_1 = \frac{1}{2}(300\ \text{kg})(10.12\ \text{m/s})^2 = 1.54\times10^4$ J. Assume that the two heroes drop from a small height, so their kinetic energy just before the wagon can be neglected compared to K_1 of the wagon. $K_2 = \frac{1}{2}(435\ \text{kg})(6.98\ \text{m/s})^2 = 1.06\times10^4$ J. The kinetic energy of the system decreases by $K_1 - K_2 = 4.8\times10^3$ J.

© Copyright 2012 Pearson Education, Inc. All rights reserved. This material is protected under all copyright laws as they currently exist. No portion of this material may be reproduced, in any form or by any means, without permission in writing from the publisher.

EVALUATE: The wagon slows down when the two heroes drop into it. The mass that is moving horizontally increases, so the speed decreases to maintain the same horizontal momentum. In the collision the vertical momentum is not conserved, because of the net external force due to the ground.

8.112. **IDENTIFY:** Gravity gives a downward external force of magnitude mg. The impulse of this force equals the change in momentum of the rocket.

SET UP: Let $+y$ be upward. Consider an infinitesimal time interval dt. In Example 8.15, $v_{ex} = 2400$ m/s and $\dfrac{dm}{dt} = -\dfrac{m_0}{120\text{ s}}$. In Example 8.16, $m = m_0/4$ after $t = 90$ s.

EXECUTE: **(a)** The impulse-momentum theorem gives $-mgdt = (m+dm)(v+dv) + (dm)(v - v_{ex}) - mv$.

This simplifies to $-mgdt = mdv + v_{ex}dm$ and $m\dfrac{dv}{dt} = -v_{ex}\dfrac{dm}{dt} - mg$.

(b) $a = \dfrac{dv}{dt} = -\dfrac{v_{ex}}{m}\dfrac{dm}{dt} - g$.

(c) At $t = 0$, $a = -\dfrac{v_{ex}}{m_0}\dfrac{dm}{dt} - g = -(2400\text{ m/s})\left(-\dfrac{1}{120\text{ s}}\right) - 9.80\text{ m/s}^2 = 10.2\text{ m/s}^2$.

(d) $dv = -\dfrac{v_{ex}}{m}dm - gdt$. Integrating gives $v - v_0 = +v_{ex}\ln\dfrac{m_0}{m} - gt$. $v_0 = 0$ and

$v = +(2400\text{ m/s})\ln 4 - (9.80\text{ m/s}^2)(90\text{ s}) = 2445\text{ m/s}$.

EVALUATE: Both the initial acceleration in Example 8.15 and the final speed of the rocket in Example 8.16 are reduced by the presence of gravity.

8.113. **IDENTIFY** and **SET UP:** Apply Eq. 8.40 to the single-stage rocket and to each stage of the two-stage rocket.

(a) EXECUTE: $v - v_0 = v_{ex}\ln(m_0/m)$; $v_0 = 0$ so $v = v_{ex}\ln(m_0/m)$

The total initial mass of the rocket is $m_0 = 12{,}000\text{ kg} + 1000\text{ kg} = 13{,}000$ kg. Of this, $9000\text{ kg} + 700\text{ kg} = 9700$ kg is fuel, so the mass m left after all the fuel is burned is $13{,}000\text{ kg} - 9700\text{ kg} = 3300$ kg.

$$v = v_{ex}\ln(13{,}000\text{ kg}/3300\text{ kg}) = 1.37v_{ex}.$$

(b) First stage: $v = v_{ex}\ln(m_0/m)$

$m_0 = 13{,}000$ kg

The first stage has 9000 kg of fuel, so the mass left after the first stage fuel has burned is $13{,}000\text{ kg} - 9000\text{ kg} = 4000$ kg.

$$v = v_{ex}\ln(13{,}000\text{ kg}/4000\text{ kg}) = 1.18v_{ex}.$$

(c) Second stage: $m_0 = 1000$ kg, $m = 1000\text{ kg} - 700\text{ kg} = 300$ kg.

$$v = v_0 + v_{ex}\ln(m_0/m) = 1.18v_{ex} + v_{ex}\ln(1000\text{ kg}/300\text{ kg}) = 2.38v_{ex}.$$

(d) $v = 7.00$ km/s

$$v_{ex} = v/2.38 = (7.00\text{ km/s})/2.38 = 2.94\text{ km/s}.$$

EVALUATE: The two-stage rocket achieves a greater final speed because it jettisons the left-over mass of the first stage before the second-state fires and this reduces the final m and increases m_0/m.

8.114. **IDENTIFY:** From our analysis of motion with constant acceleration, if $v = at$ and a is constant, then $x - x_0 = v_0t + \frac{1}{2}at^2$.

SET UP: Take $v_0 = 0$, $x_0 = 0$ and let $+x$ downward.

EXECUTE: **(a)** $\dfrac{dv}{dt} = a$, $v = at$ and $x = \frac{1}{2}at^2$. Substituting into $xg = x\dfrac{dv}{dt} + v^2$ gives

$\frac{1}{2}at^2g = \frac{1}{2}at^2a + a^2t^2 = \frac{3}{2}a^2t^2$. The nonzero solution is $a = g/3$.

© Copyright 2012 Pearson Education, Inc. All rights reserved. This material is protected under all copyright laws as they currently exist. No portion of this material may be reproduced, in any form or by any means, without permission in writing from the publisher.

(b) $x = \frac{1}{2}at^2 = \frac{1}{6}gt^2 = \frac{1}{6}(9.80\text{ m/s}^2)(3.00\text{ s})^2 = 14.7\text{ m}.$

(c) $m = kx = (2.00\text{ g/m})(14.7\text{ m}) = 29.4\text{ g}.$

EVALUATE: The acceleration is less than g because the small water droplets are initially at rest, before they adhere to the falling drop. The small droplets are suspended by buoyant forces that we ignore for the raindrops.

8.115. **IDENTIFY** and **SET UP:** $dm = \rho dV$. $dV = Adx$. Since the thin rod lies along the x axis, $y_{\text{cm}} = 0$. The mass of the rod is given by $M = \int dm$.

EXECUTE: **(a)** $x_{\text{cm}} = \frac{1}{M}\int_0^L xdm = \frac{\rho}{M}A\int_0^L xdx = \frac{\rho A}{M}\frac{L^2}{2}$. The volume of the rod is AL and $M = \rho AL$.

$x_{\text{cm}} = \frac{\rho AL^2}{2\rho AL} = \frac{L}{2}$. The center of mass of the uniform rod is at its geometrical center, midway between its ends.

(b) $x_{\text{cm}} = \frac{1}{M}\int_0^L xdm = \frac{1}{M}\int_0^L x\rho Adx = \frac{A\alpha}{M}\int_0^L x^2dx = \frac{A\alpha L^3}{3M}$. $M = \int dm = \int_0^L \rho Adx = \alpha A\int_0^L xdx = \frac{\alpha AL^2}{2}$.

Therefore, $x_{\text{cm}} = \left(\frac{A\alpha L^3}{3}\right)\left(\frac{2}{\alpha AL^2}\right) = \frac{2L}{3}$.

EVALUATE: When the density increases with x, the center of mass is to the right of the center of the rod.

8.116. **IDENTIFY:** $x_{\text{cm}} = \frac{1}{M}\int xdm$ and $y_{\text{cm}} = \frac{1}{M}\int ydm$. At the upper surface of the plate, $y^2 + x^2 = a^2$.

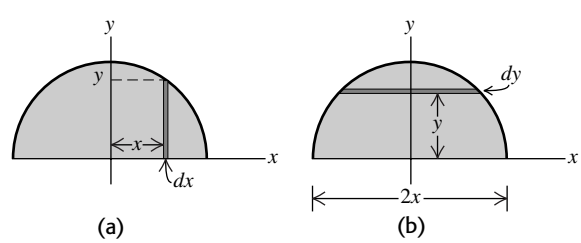

Figure 8.116

SET UP: To find x_{cm}, divide the plate into thin strips parallel to the y-axis, as shown in Figure 8.116a. To find y_{cm}, divide the plate into thin strips parallel to the x-axis as shown in Figure 8.116b. The plate has volume one-half that of a circular disk, so $V = \frac{1}{2}\pi a^2 t$ and $M = \frac{1}{2}\rho\pi a^2 t$.

EXECUTE: In Figure 8.116a each strip has length $y = \sqrt{a^2 - x^2}$. $x_{\text{cm}} = \frac{1}{M}\int xdm$, where

$dm = \rho tydx = \rho t\sqrt{a^2 - x^2}dx$. $x_{\text{cm}} = \frac{\rho t}{M}\int_{-a}^{a} x\sqrt{a^2 - x^2}dx = 0$, since the integrand is an odd function of x.

$x_{\text{cm}} = 0$ because of symmetry. In Figure 8.116b each strip has length $2x = 2\sqrt{a^2 - y^2}$. $y_{\text{cm}} = \frac{1}{M}\int ydm$,

where $dm = 2\rho txdy = 2\rho t\sqrt{a^2 - y^2}dy$. $y_{\text{cm}} = \frac{2\rho t}{M}\int_{-a}^{a} y\sqrt{a^2 - y^2}dy$. The integral can be evaluated using

$u = a^2 - y^2$, $du = -2ydy$. This substitution gives

$$y_{\text{cm}} = \frac{2\rho t}{M}\left(-\frac{1}{2}\right)\int_{a^2}^{0} u^{1/2}du = \frac{2\rho ta^3}{3M} = \left(\frac{2\rho ta^3}{3}\right)\left(\frac{2}{\rho\pi a^2 t}\right) = \frac{4a}{3\pi}.$$

EVALUATE: $\frac{4}{3\pi} = 0.424$. y_{cm} is less than $a/2$, as expected, since the plate becomes wider as y decreases.

© Copyright 2012 Pearson Education, Inc. All rights reserved. This material is protected under all copyright laws as they currently exist. No portion of this material may be reproduced, in any form or by any means, without permission in writing from the publisher.